Date:_____ Name:_____

Measurement of Length Using Non-standard Unit

Use this Magic Wand to measure the objects:

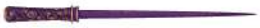

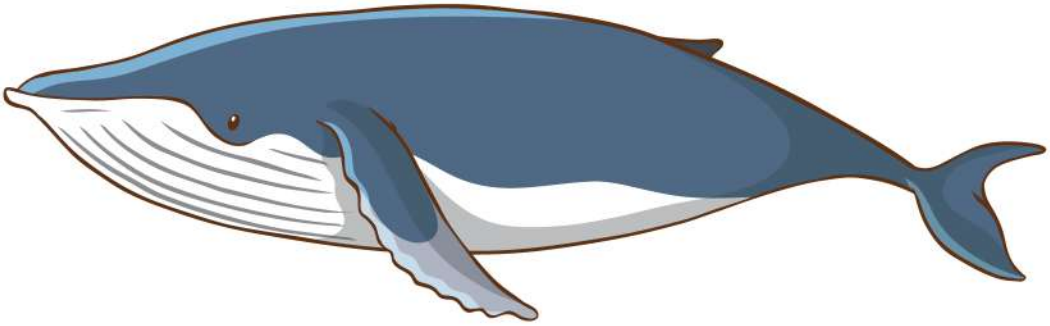

Length of the whale: 4 wands

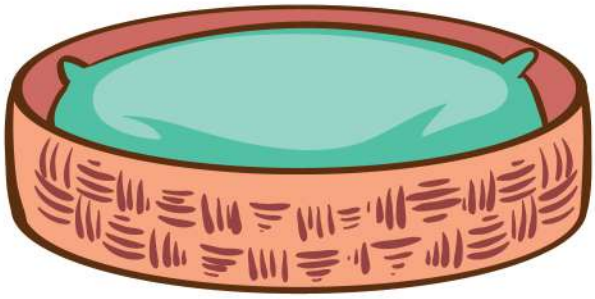

Length of the basket bed: _____ wands

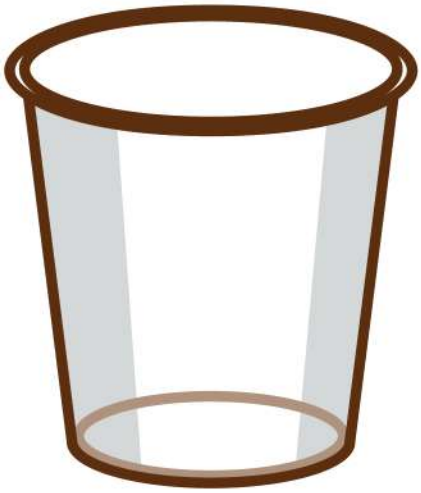

Height of the glass: _____ wands

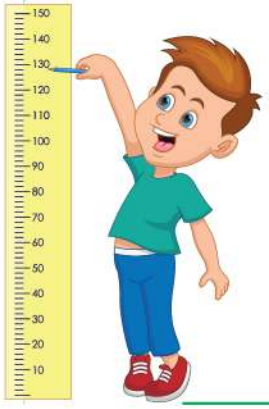

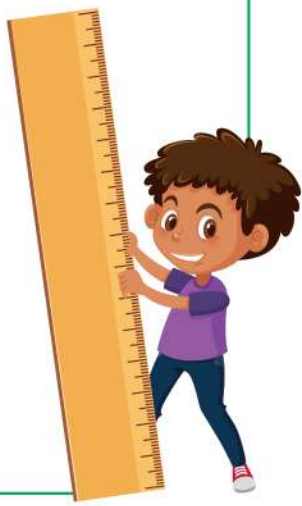