Name : _____ Date : _____

Identify Quadrilateral Shape

Here are some quadrilateral shapes on the worksheet. Can you identify them?

1. 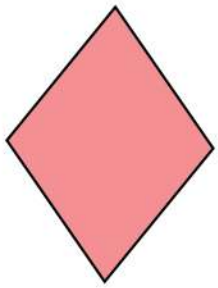

_____

2. 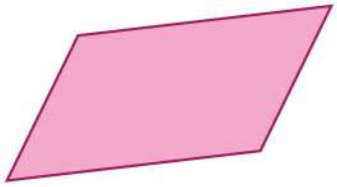

_____

3. 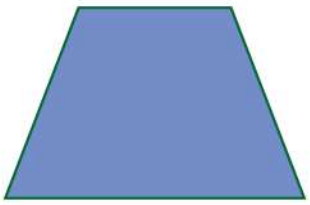

_____

4. 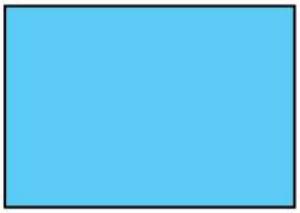

_____

5. 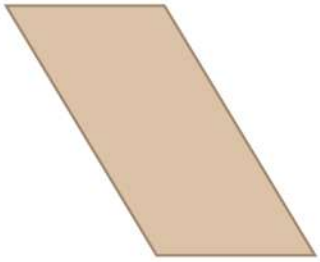

_____

6. 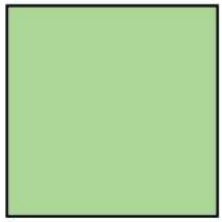

_____

7. 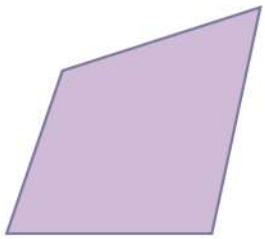

_____

8. 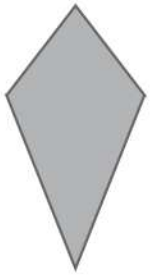

_____

Brainor
Free Teaching Worksheets for Kids