Date:_____ Name:_____

Using a Magic Wand to Measure the Lengths

Use this Magic Wand to measure the objects:

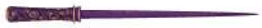

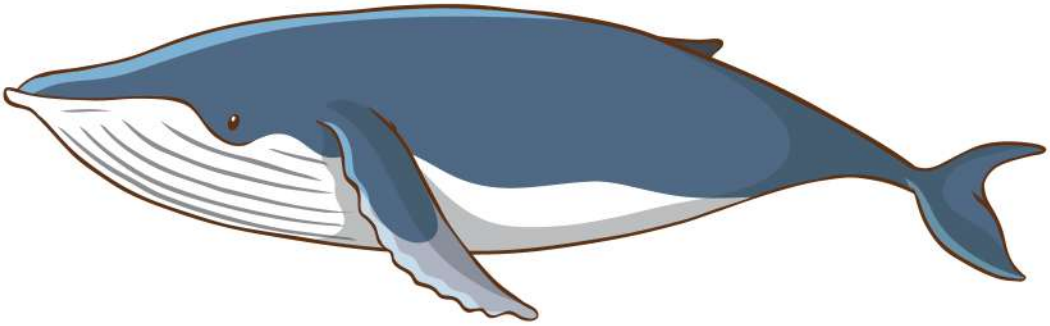

Length of the whale: 4 wands

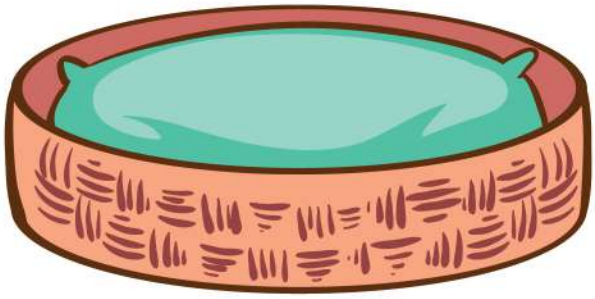

Length of the basket bed: _____ wands

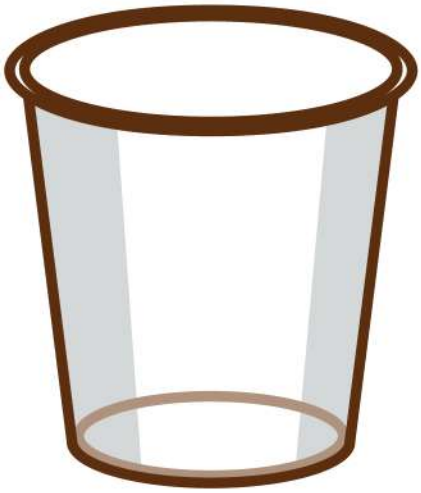

Height of the glass: _____ wands

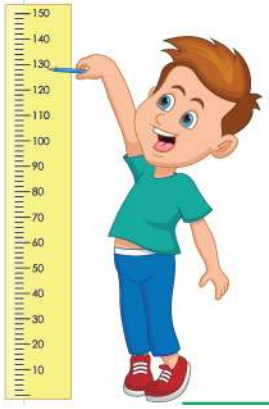

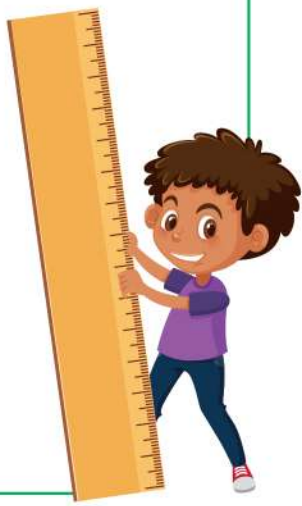

Brainor
Free Teaching Worksheets for Kids