Name : _____ Date : _____

Identify and Choose Correct 3D Shape Name

Here are some 3D shapes on the worksheet. Can you identify and choose correct 3D shape name?

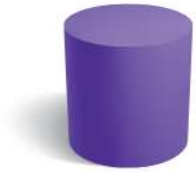	CYLINDER	SPHERE	SQUARE PYRAMID
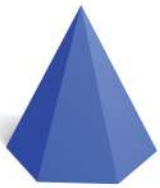	OCTAHONAL PRISM	ELIPSOID	HEXAGONAL PYRAMID
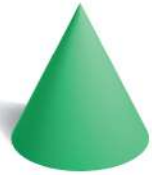	CONE	OCTAHONAL PRISM	RECTANGULAR PRISM
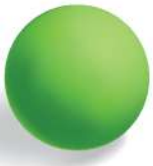	DODECAHEDRON	SPHERE	PENTAGONAL PRISM
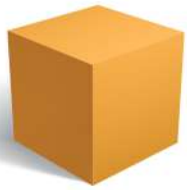	CUBE	DODECAHEDRON	SQUARE PYRAMID
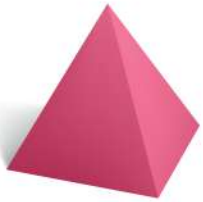	CUBE	DODECAHEDRON	SQUARE PYRAMID

Brainor Free Teaching Worksheets for Kids