Name:

Counting and Comparing Numbers to 50

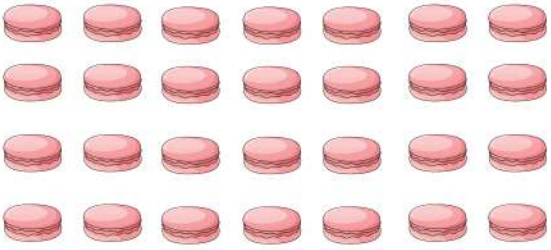

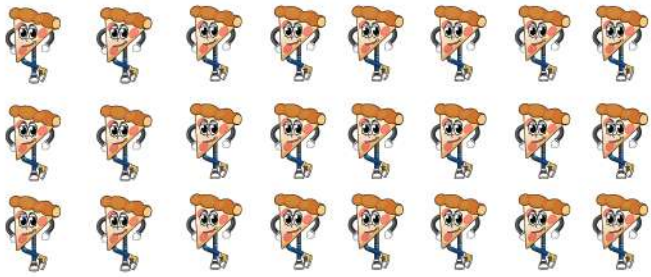

How many 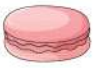 ? _____

How many 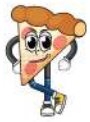 ? _____

Which one is more? ○ 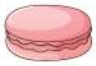 ○ 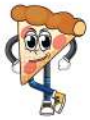

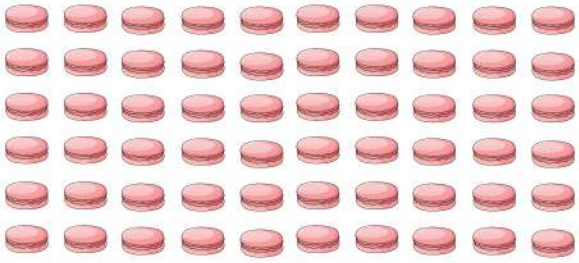

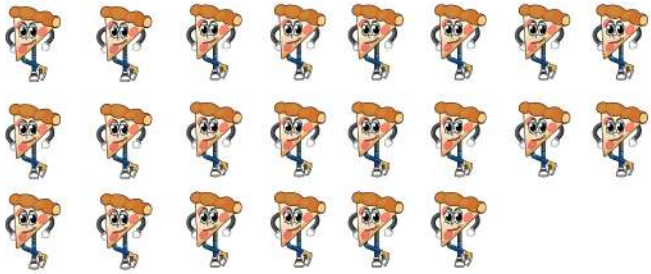

How many 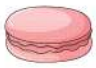 ? _____

How many 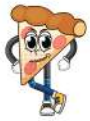 ? _____

Which one is less? ○ 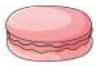 ○ 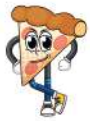

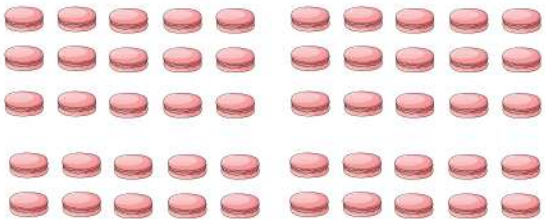

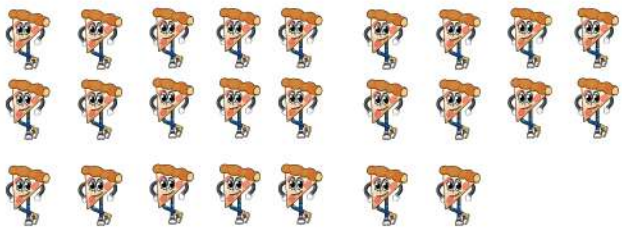

How many 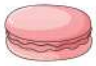 ? _____

How many 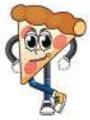 ? _____

Which one is more? ○ 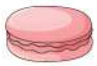 ○ 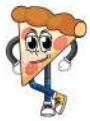

Brainor
Free Teaching Worksheets for Kids