Name: _____

# Worksheet for Matching Addition Sentences

Draw lines to match the addition picture.

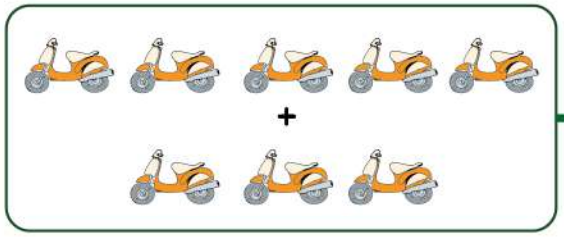

5 + 3 = 8

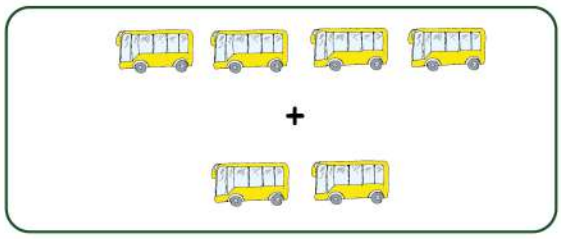

6 + 4 = 10

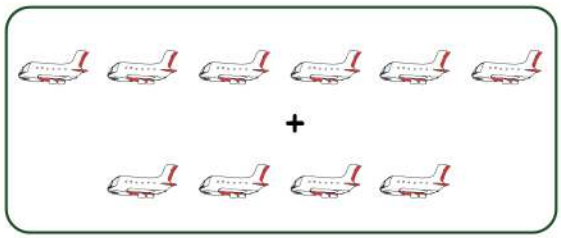

2 + 1 = 3

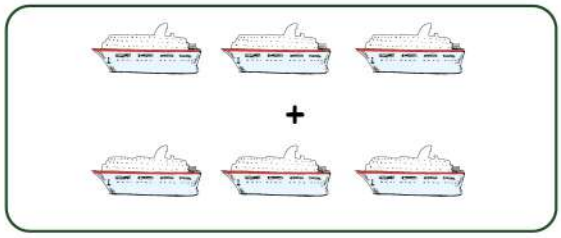

4 + 2 = 6

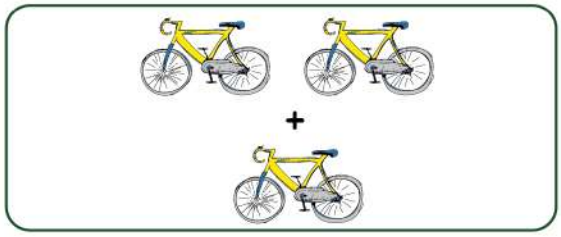

1 + 1 = 2

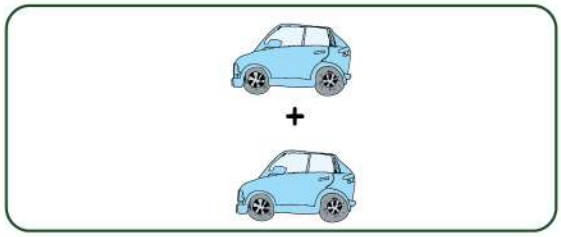

3 + 3 = 6

Brainor Free Teaching Worksheets for Kids