Name: _____

Count the Apples and Fill in the Gaps

Count the apples and then fill in the gaps with correct number of apples.

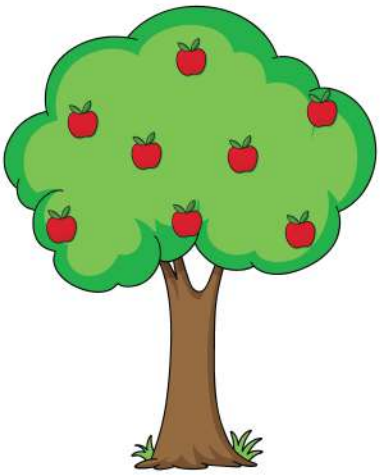

There are 8 apples.

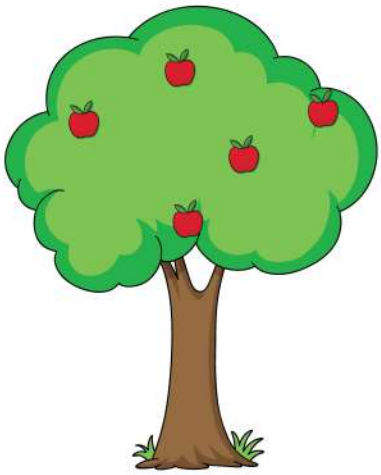

There are _____ apples.

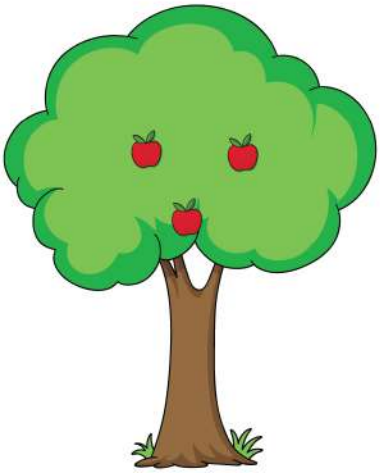

There are _____ apples.

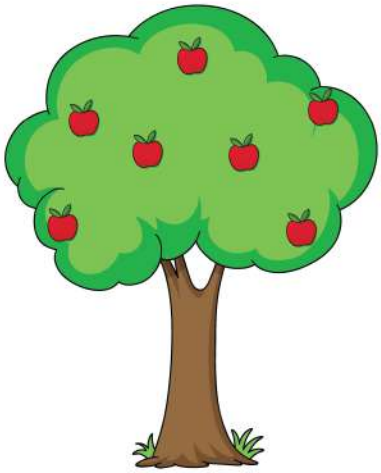

There are _____ apples.

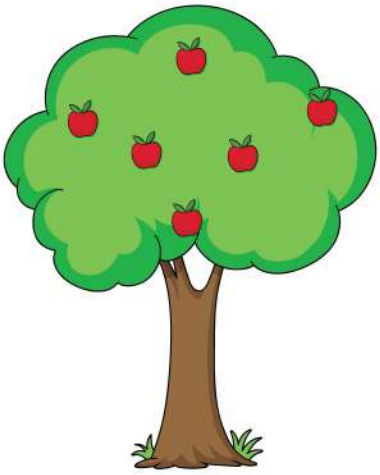

There are _____ apples.

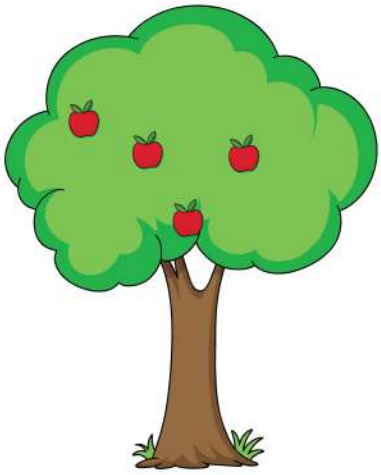

There are _____ apples.

Brainor Free Teaching Worksheets for Kids