Date: _____ Name: _____

Count and Find How Many Using Ten Frames Worksheet

11. 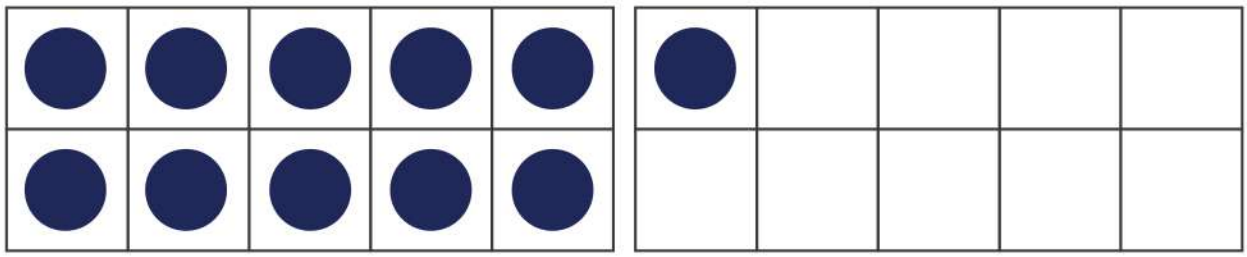 =

12. 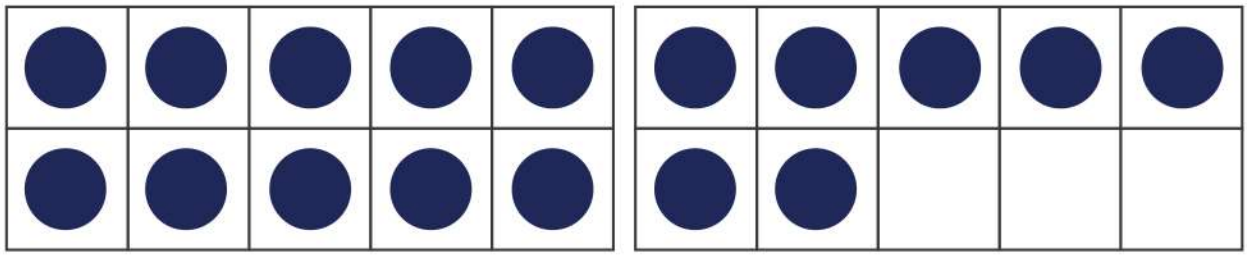 =

13. 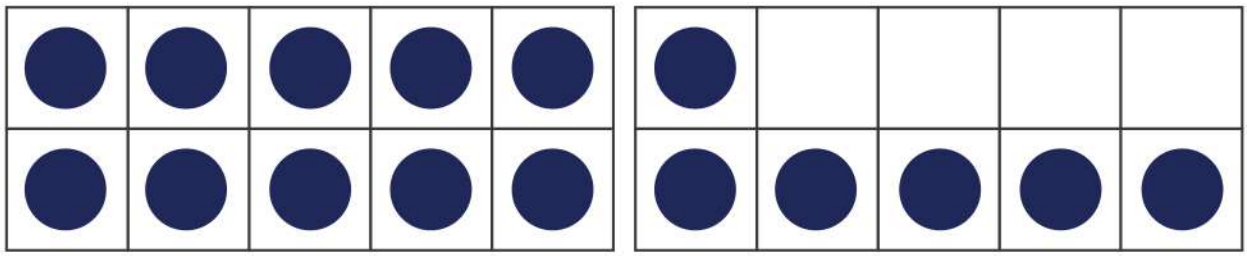 =

14. 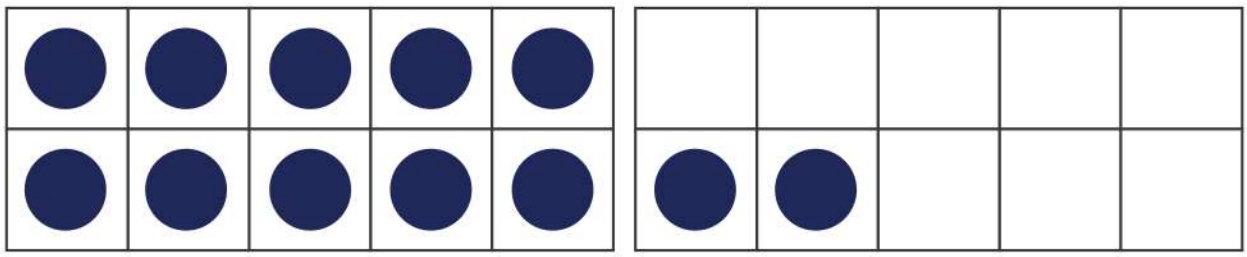 =

15. 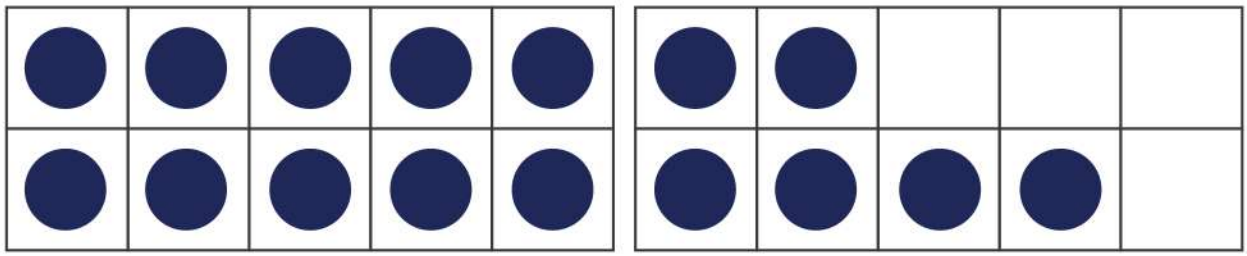 =

Brainor Free Teaching Worksheets for Kids