Name : _____ Date : _____

Clockwise Rotating 2D Shapes

Here are some 2D shapes on the worksheet. Can you rotate them according to the instructions?

	One quarter turn clockwise	Half-quarter turn clockwise	Three quarters turn clockwise	Full quarter turn clockwise
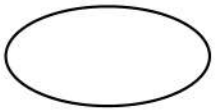				
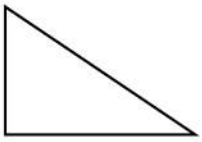				
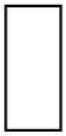				
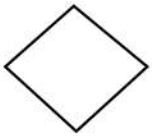				
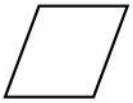				
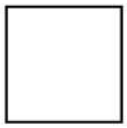				
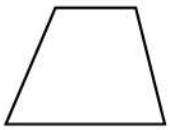				