Name : _____ Date : _____

Complete Patterns by Rotating 2D Shapes

Here are some 2D shapes on the worksheet. Can you complete patterns by rotating 2D shapes?

1. 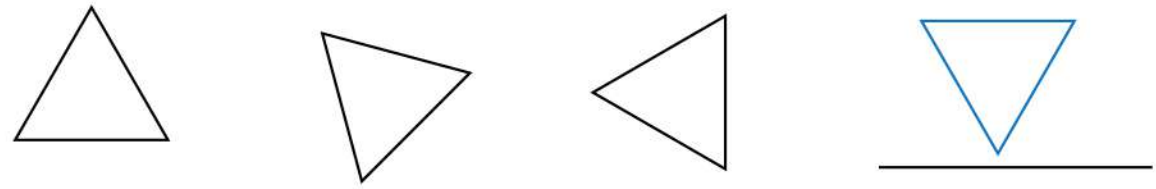

2. 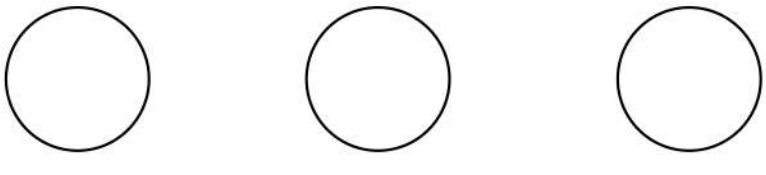

3. 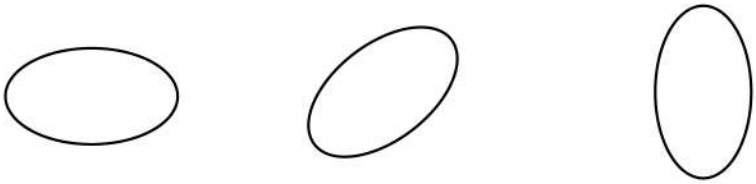

4. 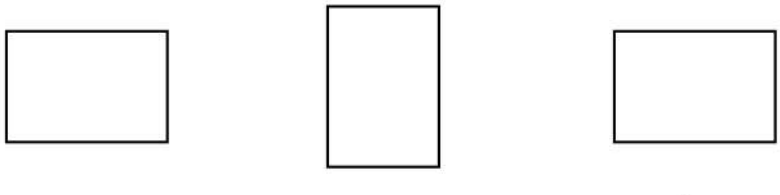

5. 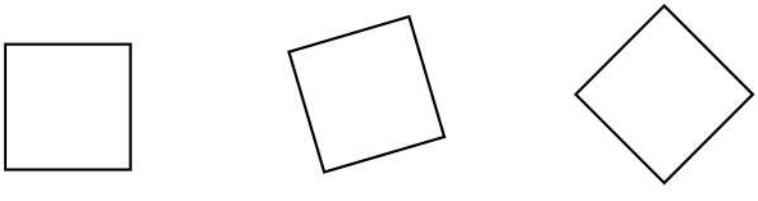

6. 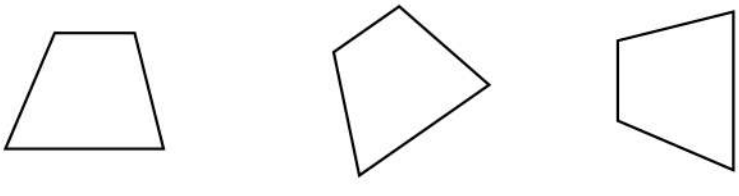

7. 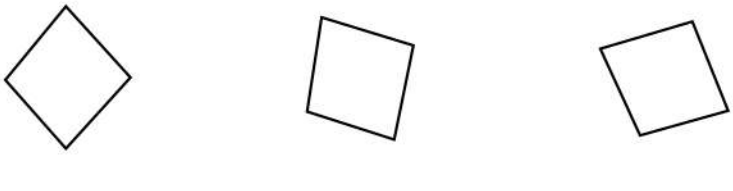

8. 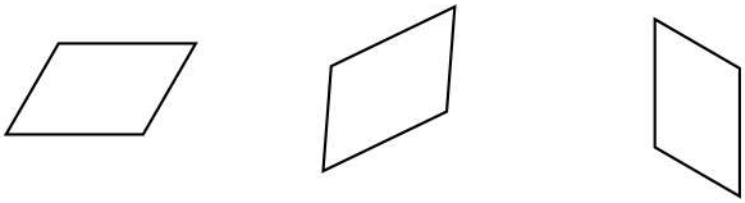