Name : _____ Date : _____

Complete Patterns by Rotating 2D Shapes

Here are some 2D shapes on the worksheet. Can you complete patterns by rotating 2D shapes?

1. 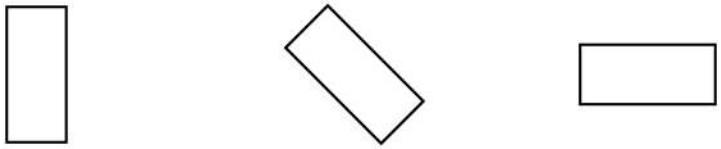

_____

2. 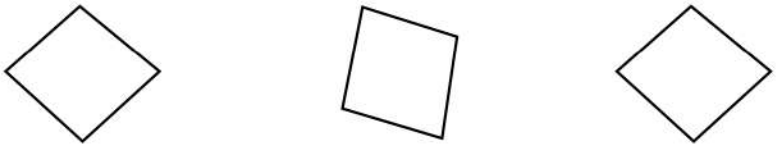

_____

3. 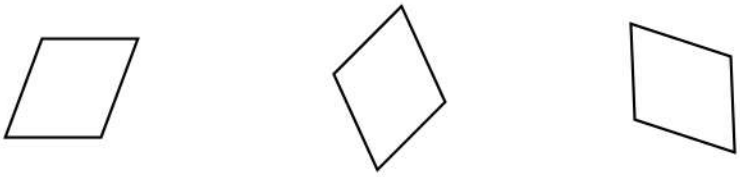

_____

4. 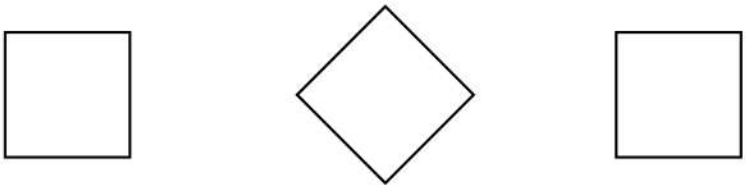

_____

5. 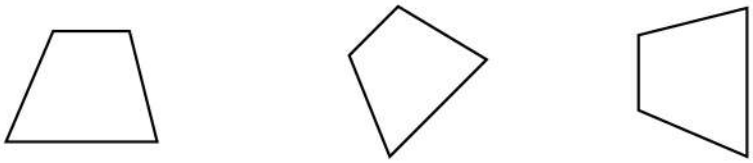

_____

6. 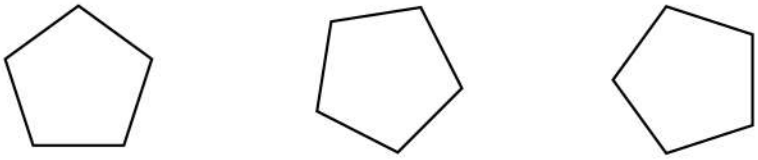

_____

7. 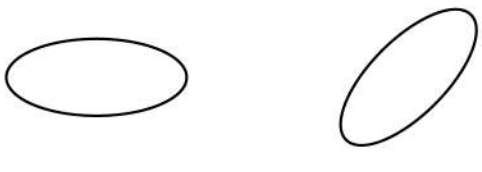

_____

8. 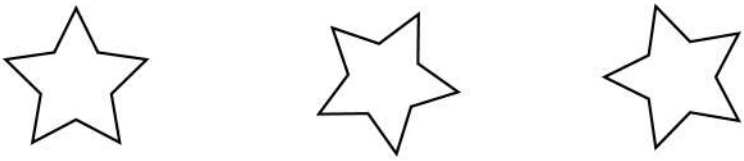

_____