Name : _____ Date : _____

Identifying and Writing 2D Shapes Rotated or Not

Here are some 2D shapes on the worksheet. Can you identify and write 2D shapes that are rotated or not?

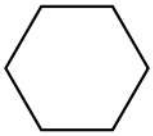	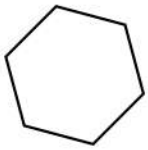	Rotated	Not Rotated
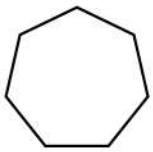	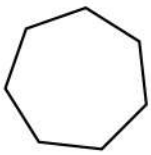	Rotated	Not Rotated
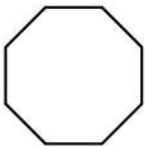	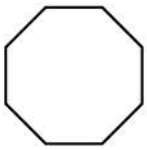	Rotated	Not Rotated
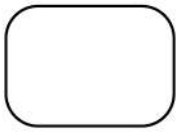	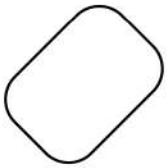	Rotated	Not Rotated
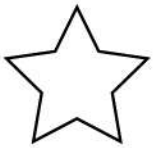	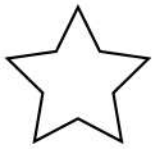	Rotated	Not Rotated
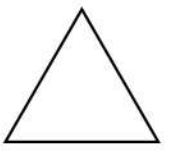	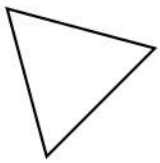	Rotated	Not Rotated
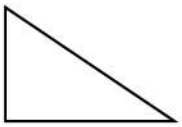	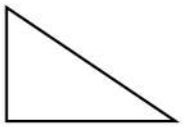	Rotated	Not Rotated
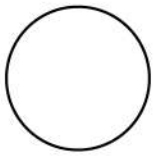	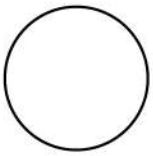	Rotated	Not Rotated