Name : _____ Date : _____

Sorting and Counting Shapes in Various Objects

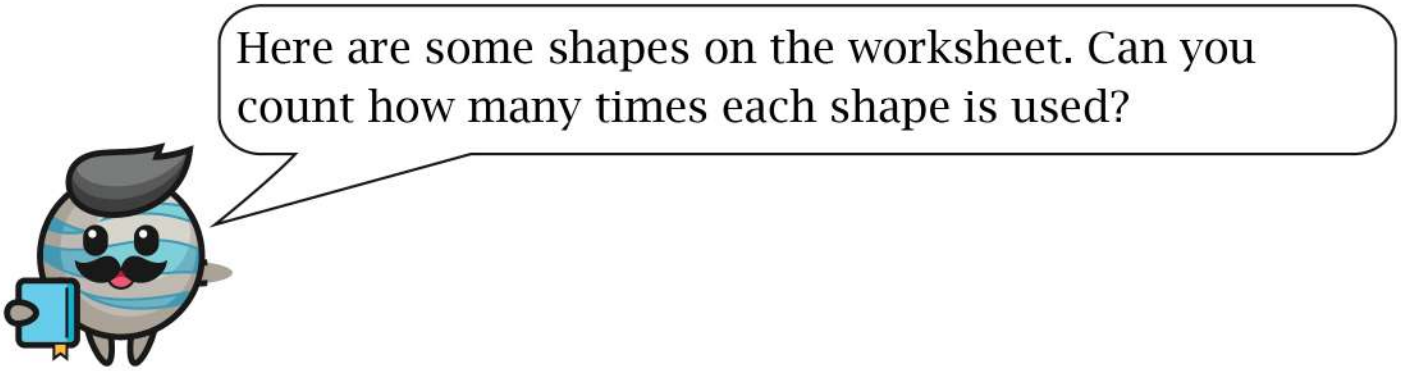

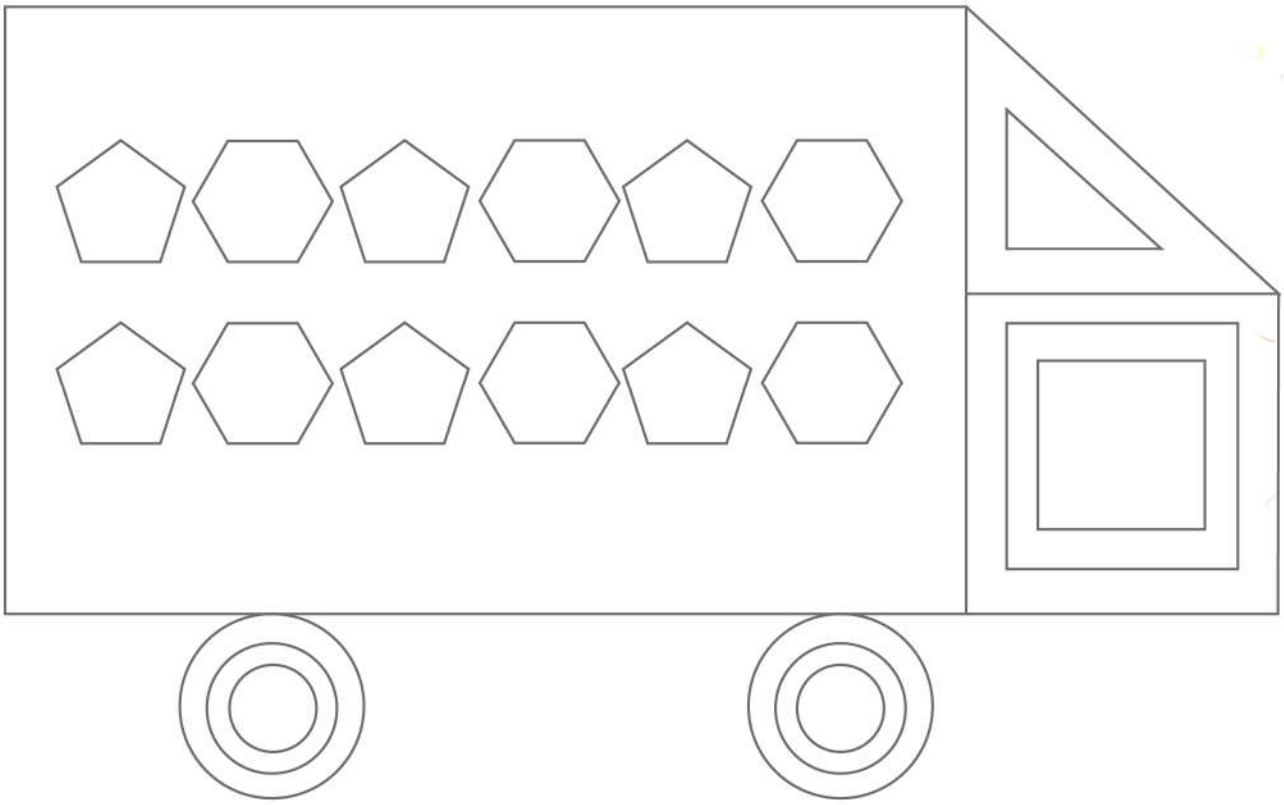

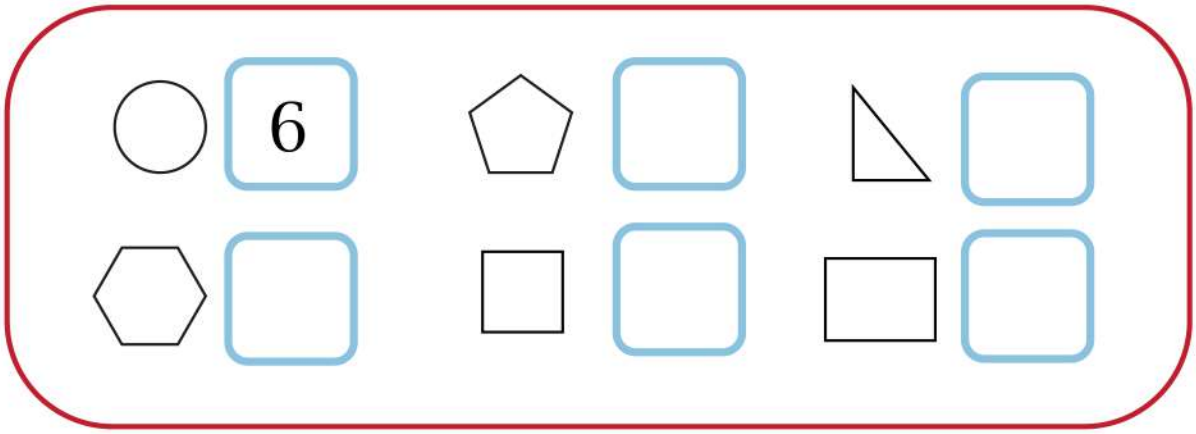

Brainor Free Teaching Worksheets for Kids