Name : _____ Date : _____

Counting and Matching Groups to Sort Same Number of Objects

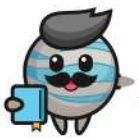

Look at each pair. Can you match groups with same number of objects?

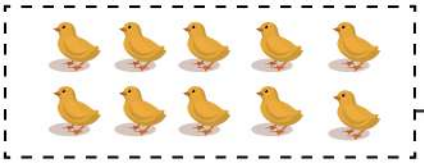

10

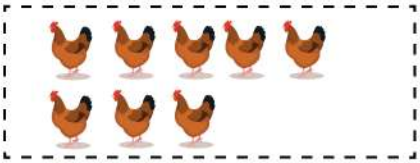

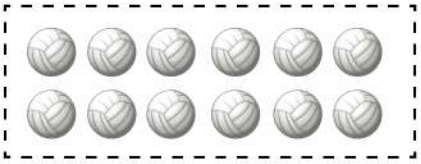

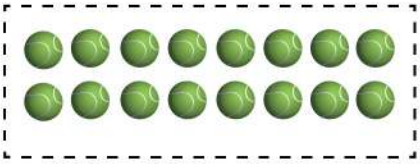

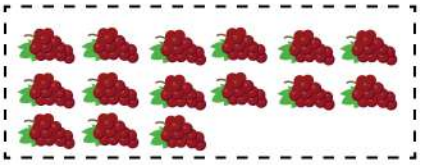

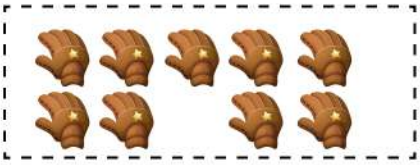

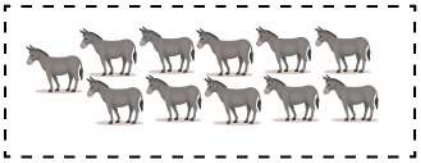

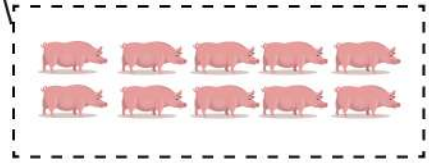

10

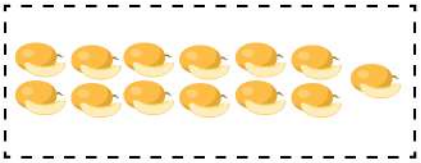

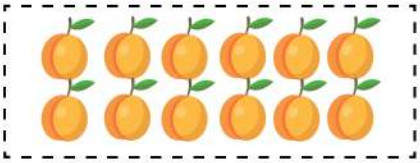

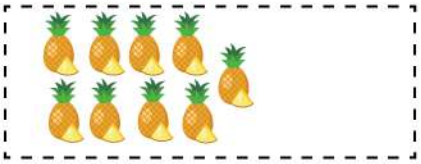

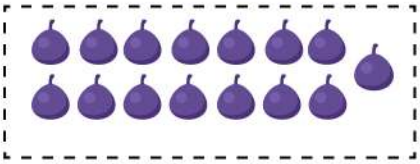

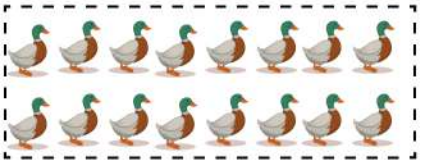

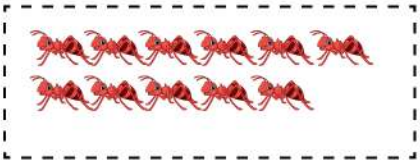

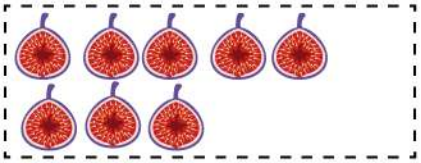

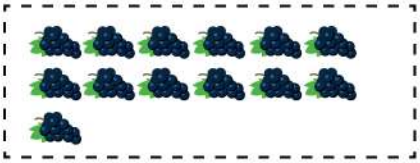

Brainor Free Teaching Worksheets for Kids