Name: _____

Worksheet for Drawing Tally Marks and Solving Word Problems

Food Items	Tally Marks
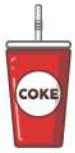 Coke	𝍸 𝍸 𝍸 𝍸 |||
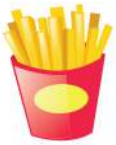 French fries	𝍸 𝍸 𝍸 𝍸 𝍸 𝍸 𝍸 𝍸
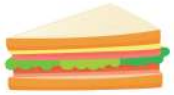 Sandwich	𝍸 𝍸 𝍸 𝍸 |
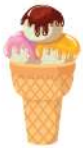 Ice-cream	||||

1. How many sandwich were sold? _____

2. Which item was sold least? _____

3. How many french fries were sold than coke? _____

4. Which item was sold most? _____

5. How many items were sold in total? _____

Brainor Free Teaching Worksheets for Kids