Name:

Vehicle Survey with Bar Graph

There is a vehicle survey of a parking place. Draw the numbers in a bar graph.

Vehicles	Numbers
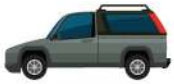	2
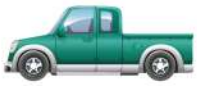	4
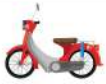	3

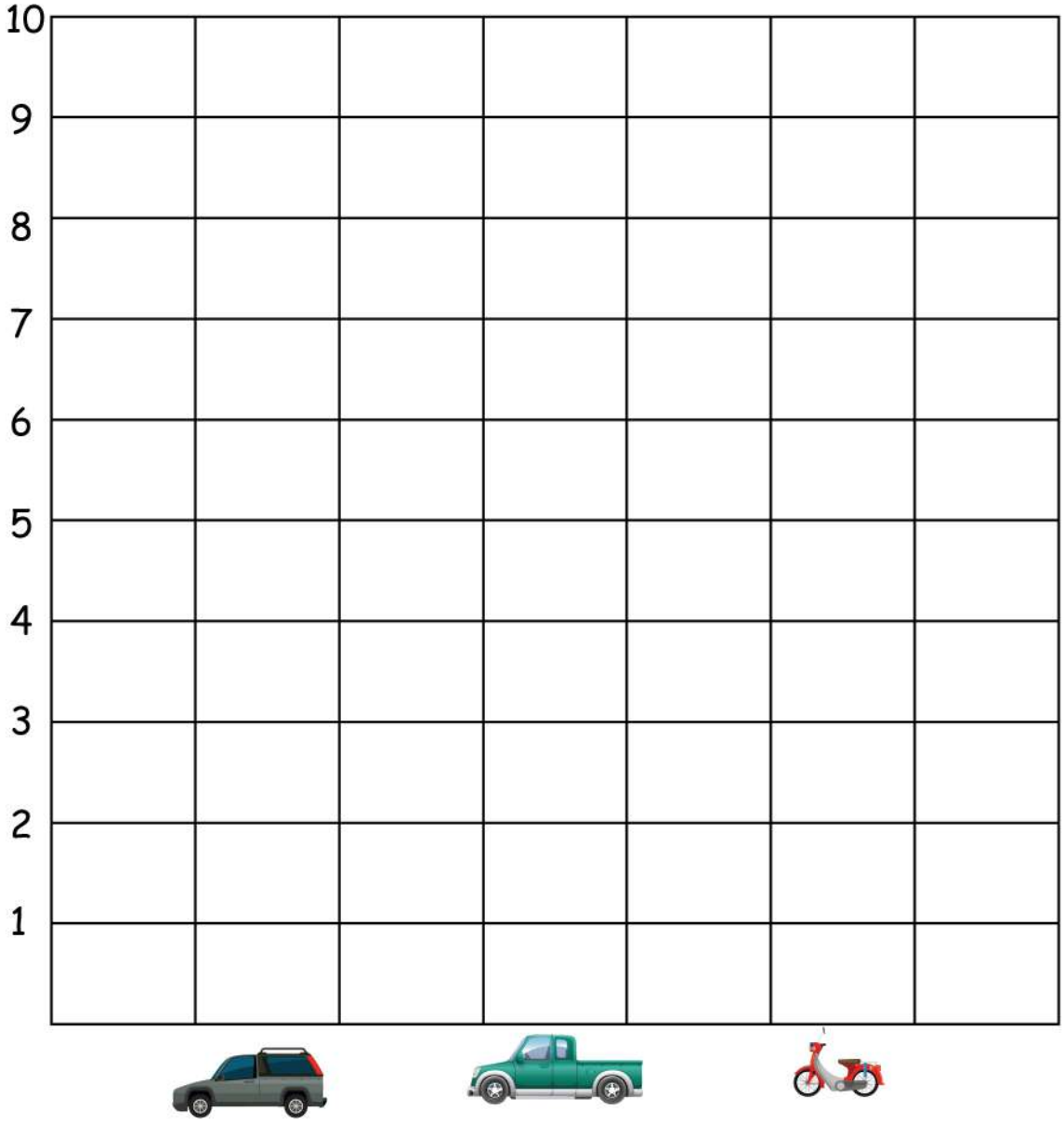

Brainor Free Teaching Worksheets for Kids