Name:

Make a Sea Shells Pictograph

Shell name	Each shell represents the value of four.
Clam	
Turbo	
Star	
Ceriths	
Murex	

Answer the following questions.

How many sea shells are there?

1. ☐ 2. ☐

3. ☐ 4. ☐

5. ☐

6.Which shell has the most?

7.Which shell has the least?

Brainor Free Teaching Worksheets for Kids