Name:

Finding Missing Tally Marks from Patterns

1) 卌 卌 卌 || 卌 卌 卌 卌 卌 卌 卌 卌 ||||
卌 卌 卌 , _____ , 卌 卌 ||| , 卌 卌 | , 卌 卌

2) 卌 卌 卌 卌 卌 卌 卌 卌 卌 卌
卌 卌 ||| , 卌 卌 , _____ , 卌 |||| , 卌 |

3) 卌 卌 卌 卌
卌 |||| , 卌 || , _____ , 卌 卌 ||| 卌 卌 | ,

4) 卌 卌 卌 卌 卌 卌 卌 || 卌 卌 卌 卌 |
卌 卌 卌 |||| , 卌 卌 卌 , _____ , 卌 ||| ,

5) 卌 卌 卌 卌 卌 卌 卌 卌 卌 卌 卌 卌 卌 卌
卌 卌 卌 卌 卌 , 卌 卌 卌 卌 , 卌 卌 卌 卌 , _____ ,
卌 卌 卌
卌 卌 卌

6) 卌 卌 卌 | 卌 卌 卌 卌 卌 卌 卌 卌 |||
卌 卌 卌 , 卌 卌 卌 , _____ , 卌 卌 卌 卌 ,
卌 卌 卌 卌 卌
卌 卌 卌 卌 ||

Brainor Free Teaching Worksheets for Kids