Name_____ Date_____

# Shopping with Quarters Worksheet

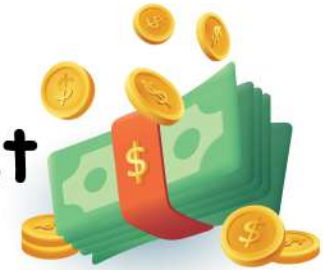

Write down the total number of quarters required to purchase each of them.

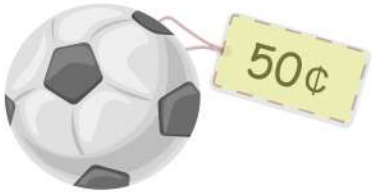


2

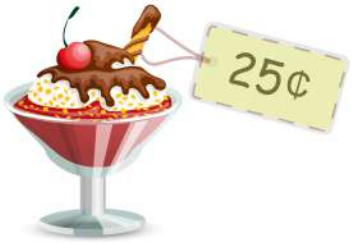


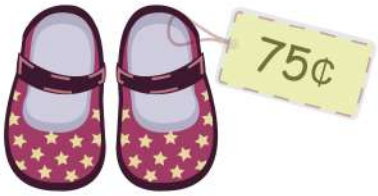


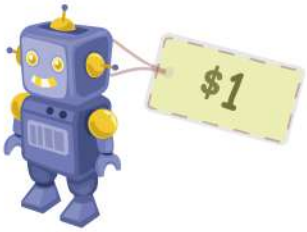


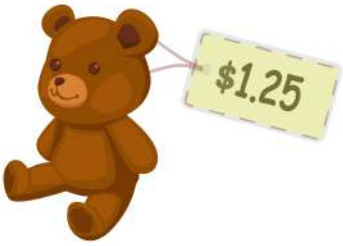


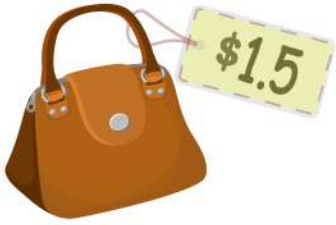


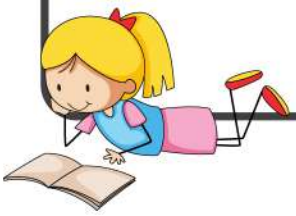

Brainor Free Teaching Worksheets for Kids