Date: _____ Name: _____

Circling Correct Number of Objects Using Given Numbers

Circle 3 tomatos.

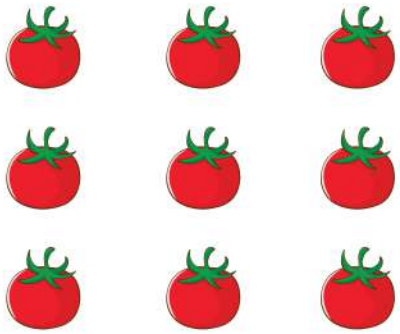

Circle 8 ice- creams.

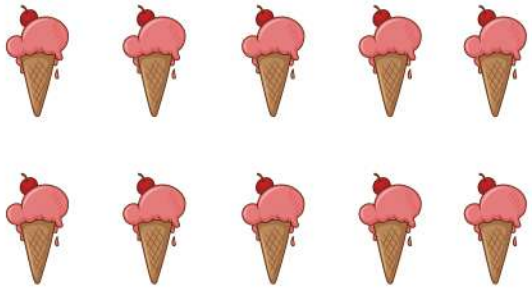

Circle 5 candles.

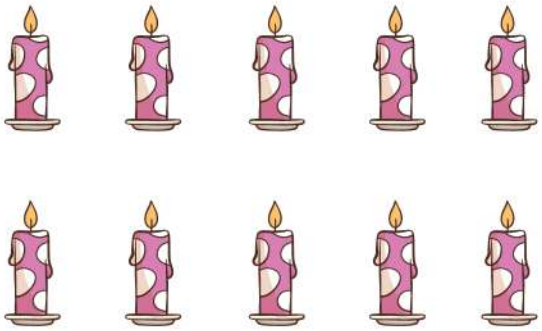

Circle 6 flowers.

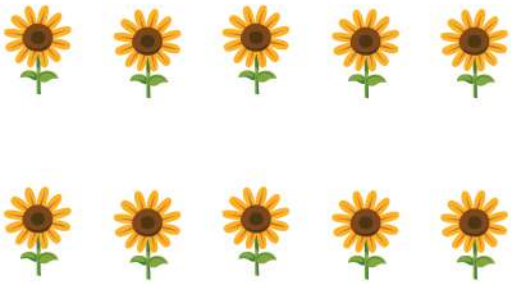

Circle 3 cars.

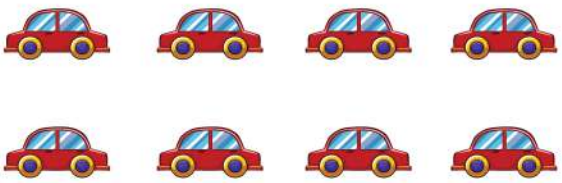

Circle 8 balls.

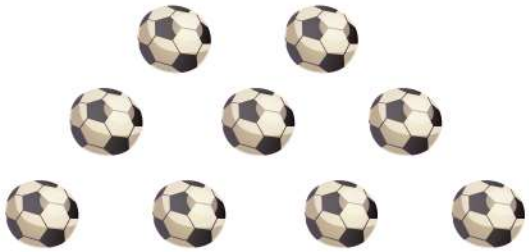

Brainor Free Teaching Worksheets for Kids