Date: _____ Name: _____

Finding How Many Objects Are Given After Counting to 10 Worksheet

How many? _____

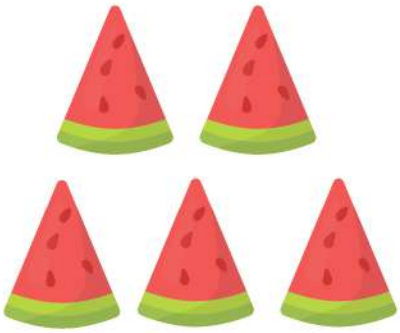

How many? _____

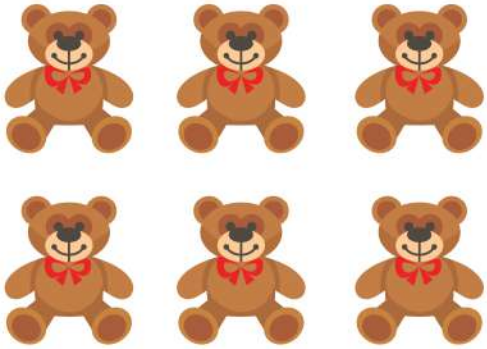

How many? _____

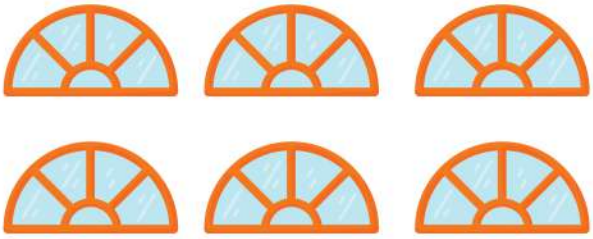

How many? _____

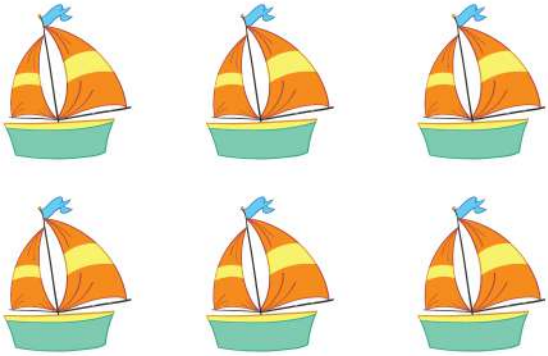

How many? _____

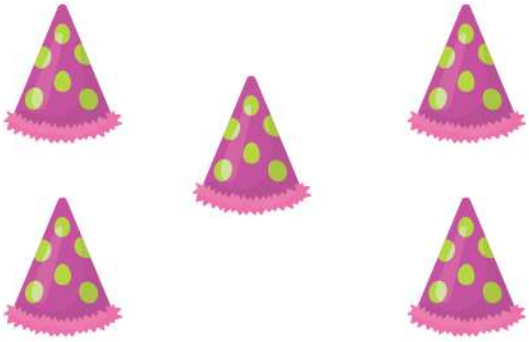

How many? _____

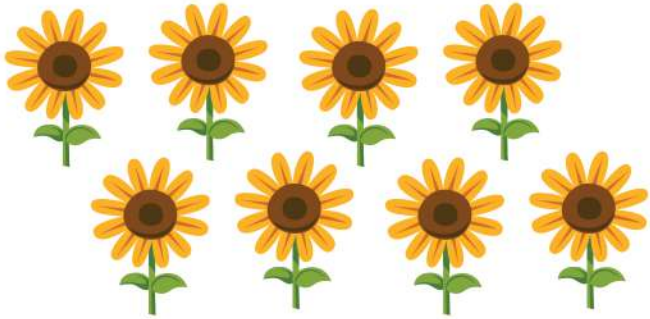

Brainor Free Teaching Worksheets for Kids