Name:_____

Penny Nickel Dime Quarter Worksheet

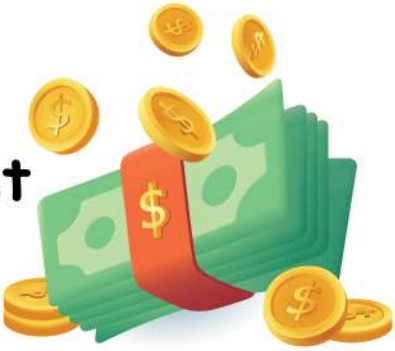

Count the coins and match them with their exact values

1. 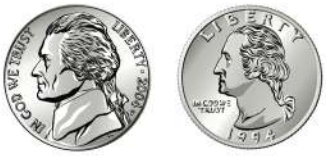

2. 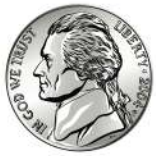

3. 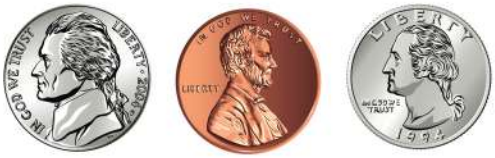

4. 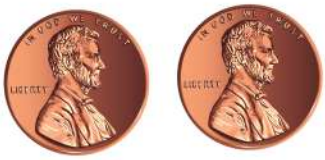

5. 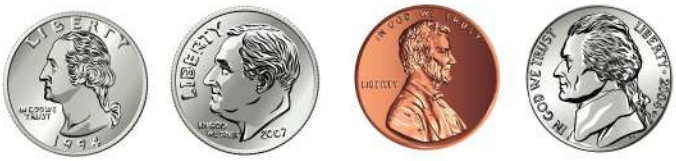

6. 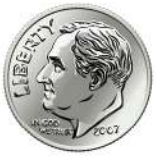

31 ¢

30 ¢

10 ¢

5 ¢

2 ¢

41 ¢

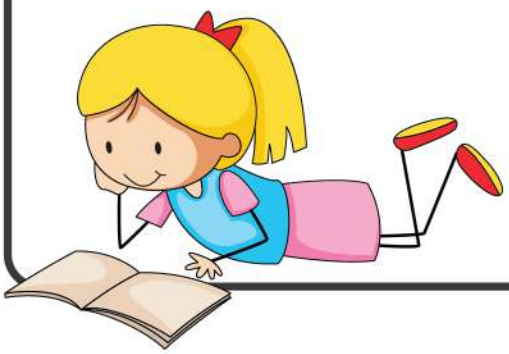

Brainor Free Teaching Worksheets for Kids