Name:_____

Penny Nickel Dime Quarter Worksheet

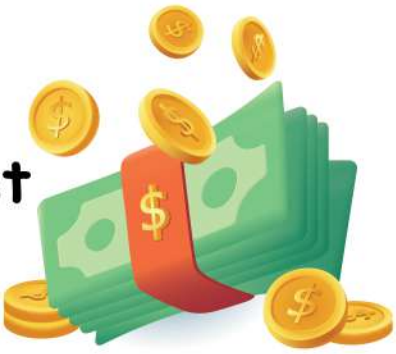

Count the coins and match them with their exact values

1. 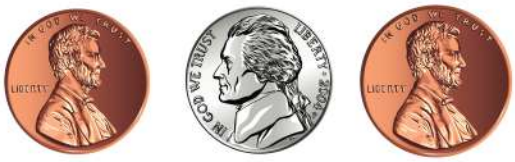 40 ¢

2. 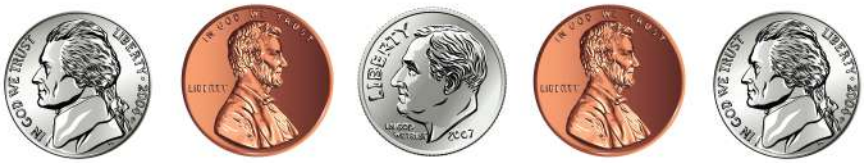 7 ¢

3. 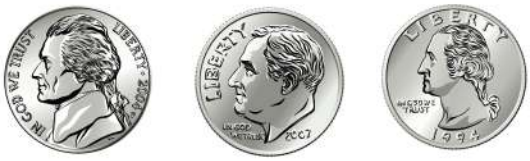 22 ¢

4. 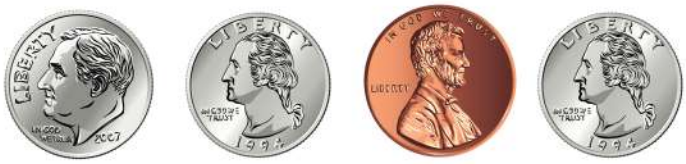 25 ¢

5. 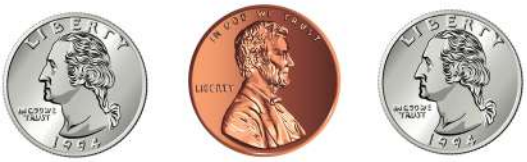 61 ¢

6. 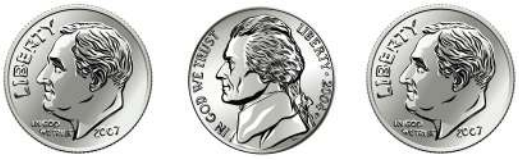 51 ¢

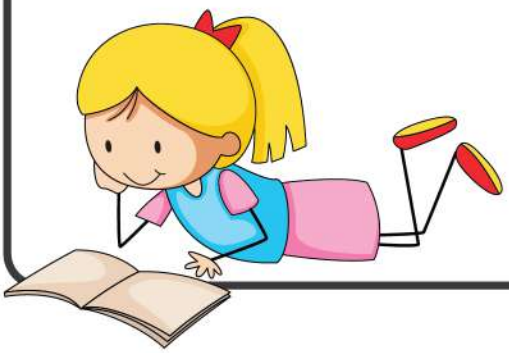

Brainor Free Teaching Worksheets for Kids