Name :

Date :

Choosing the Correct Answers of Addition and Subtraction within 10

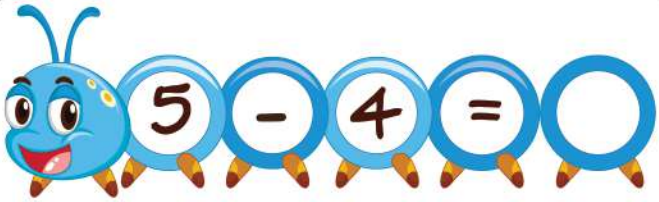

2 1 5

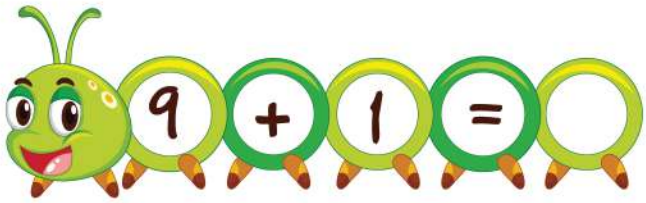

2 3 10

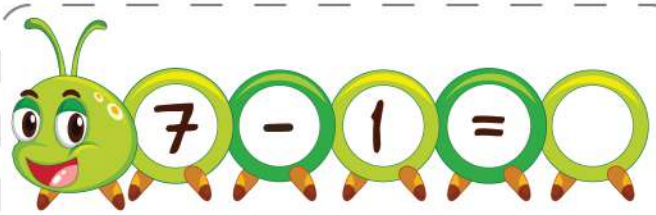

6 3 0

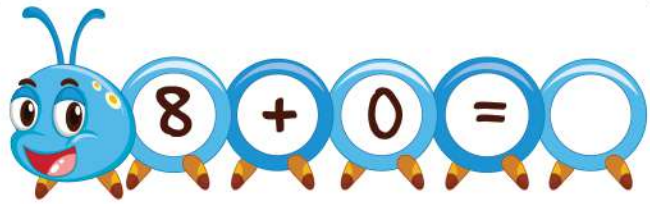

4 8 0

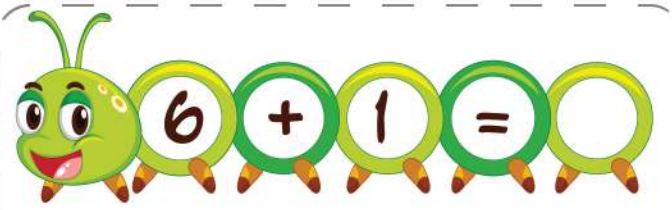

7 8 0

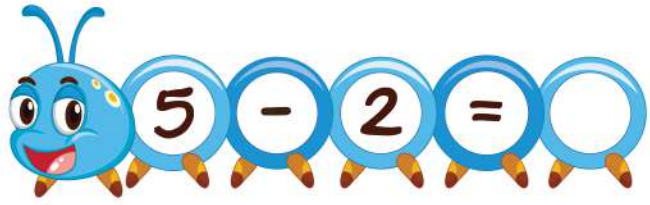

2 3 0

Brainor Free Teaching Worksheets for Kids