Name:_____

Making Changes

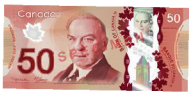

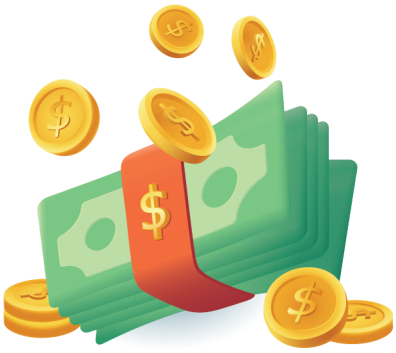

Count the Canadian coins and bills and write the change for each purchase.

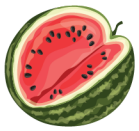 $22	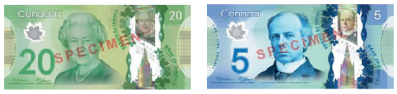	$_____
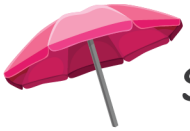 $73	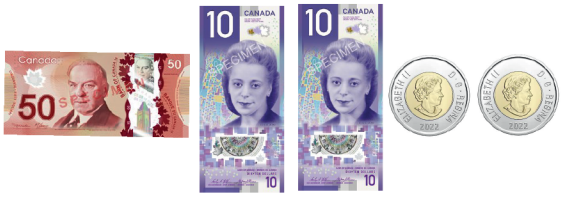	$_____
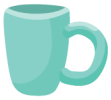 $40	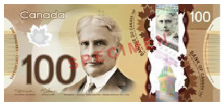	$_____
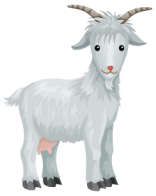 $143	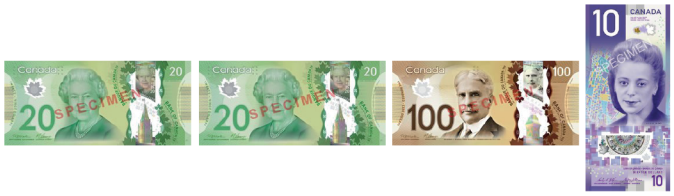	$_____
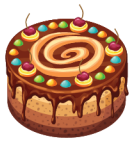 $56	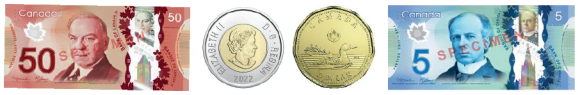	$_____
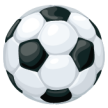 $44	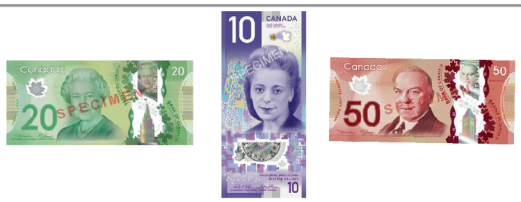	$_____

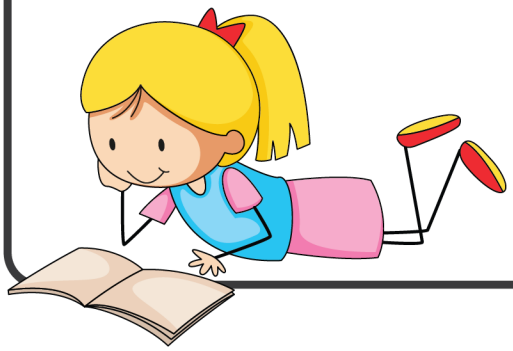

Brainor Free Teaching Worksheets for Kids