Date :

Name :

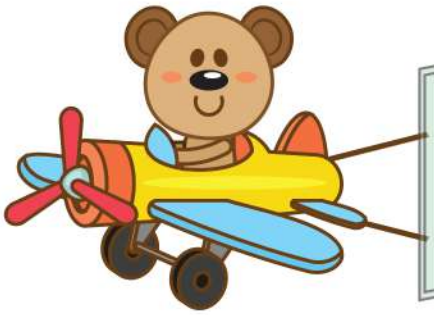

Counting and Circling a Particular Groups of Objects Worksheets

Circle the group of 5 elements.

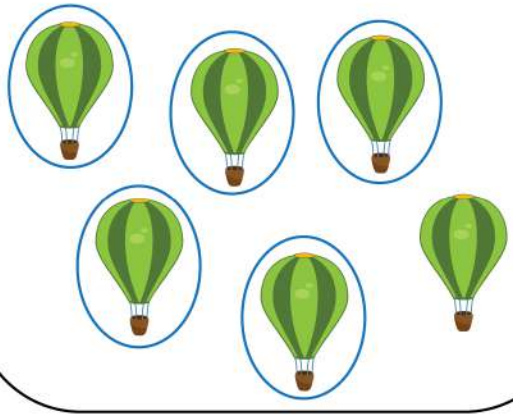

Circle the group of 2 elements.

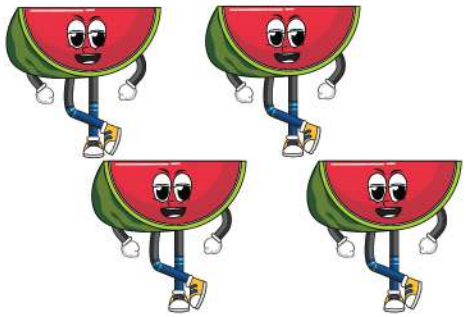

Circle the group of 18 elements.

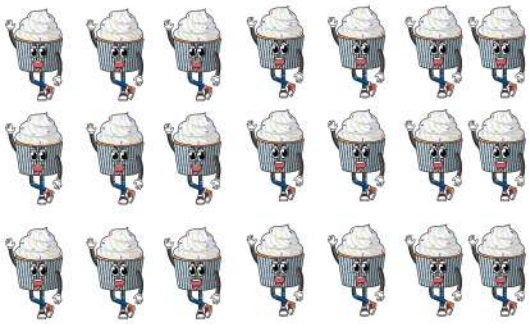

Circle the group of 14 elements.

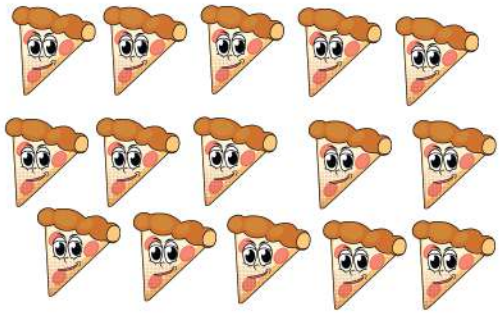

Circle the group of 6 elements.

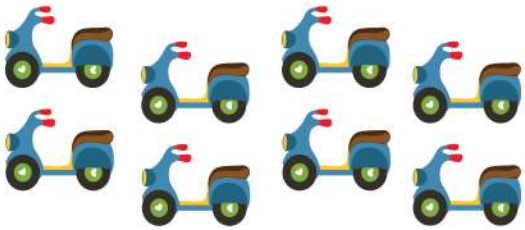

Circle the group of 9 elements.

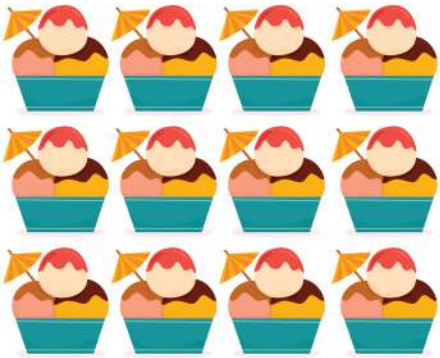

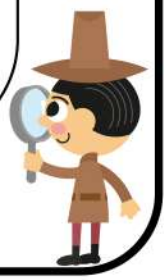

Brainor Free Teaching Worksheets for Kids