Name:_____

Making Change

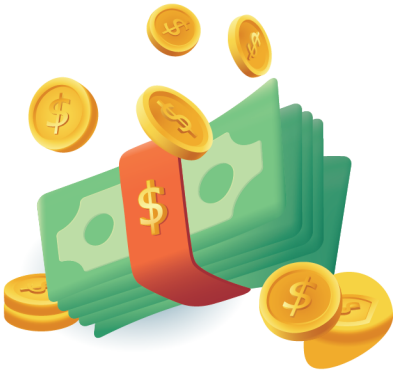

Count the Canadian coins and write the change for each purchase

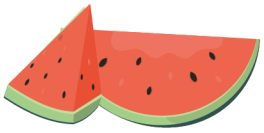	1$	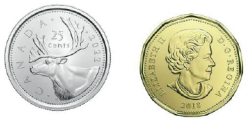	25 ¢
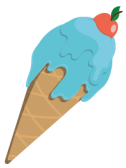	20¢	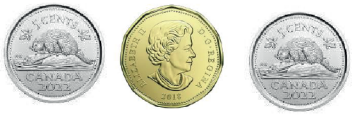	_____ ¢
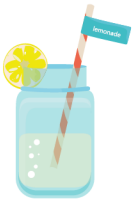	80¢	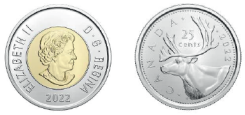	_____ ¢
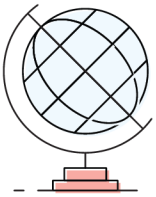	2$	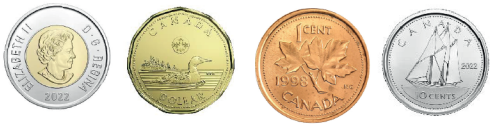	_____ ¢
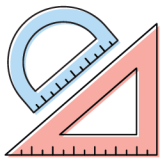	50¢	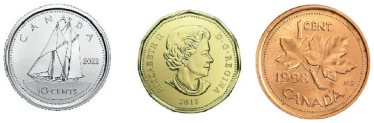	_____ ¢
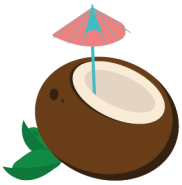	85¢	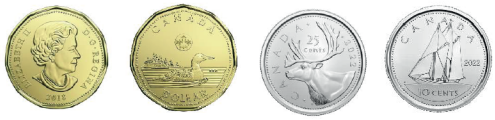	_____ ¢

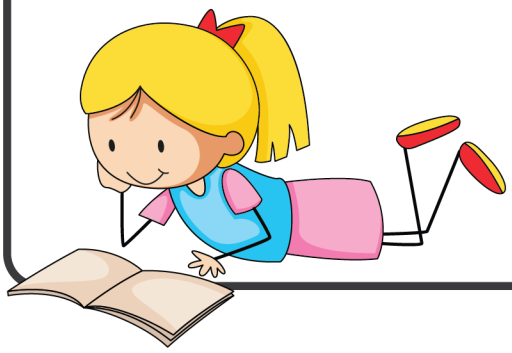

Brainor Free Teaching Worksheets for Kids