Name:_____

Making Change

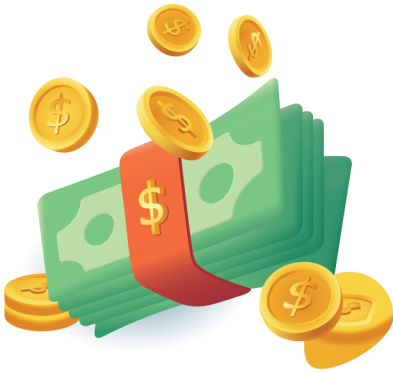

Count the Canadian coins and write the change for each purchase

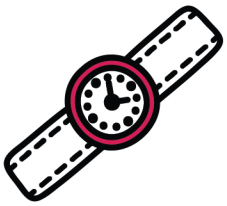	60¢	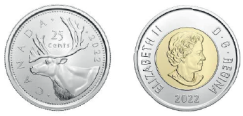	_____¢
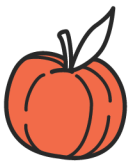	20¢	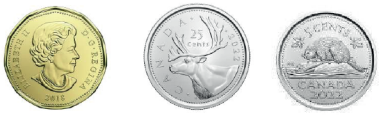	_____¢
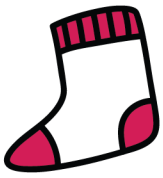	90¢	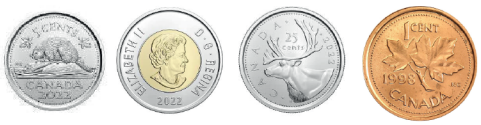	_____¢
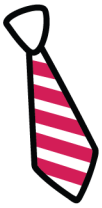	1$	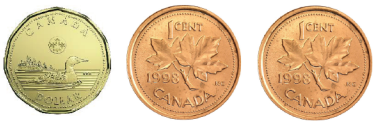	_____¢
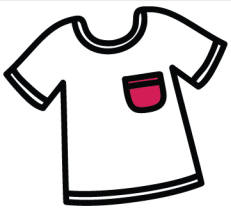	80¢	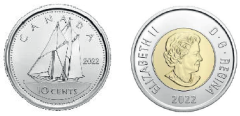	_____¢
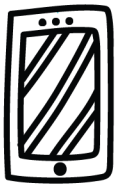	5$	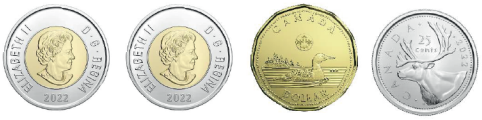	_____¢

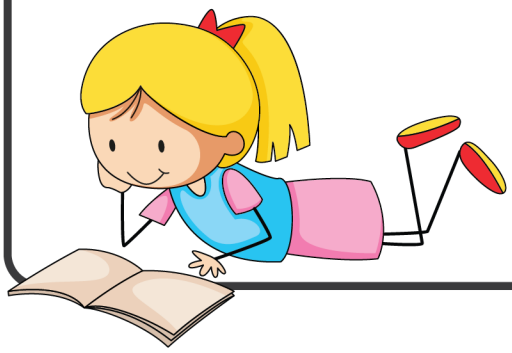

Brainor Free Teaching Worksheets for Kids