Name:_____

Making Change

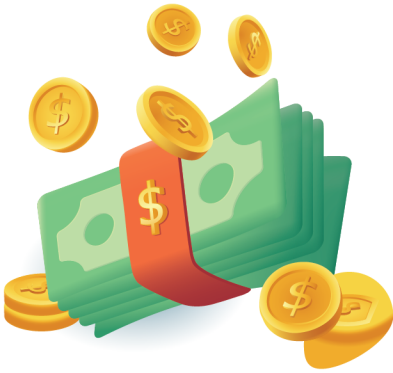

Count the Canadian coins and write the change for each purchase

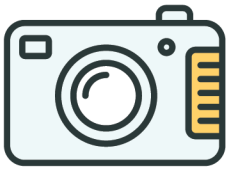	7$	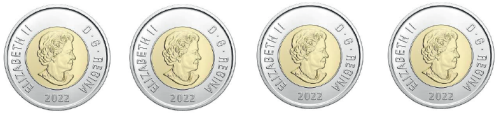	_____¢
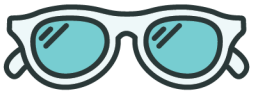	70¢	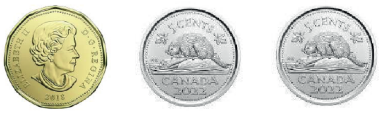	_____¢
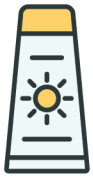	40¢	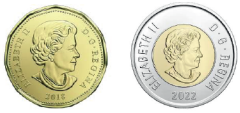	_____¢
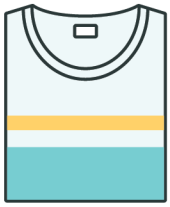	3$	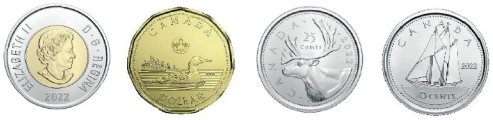	_____¢
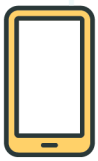	4$	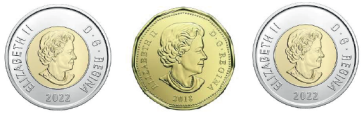	_____¢
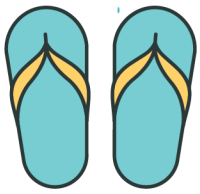	85¢	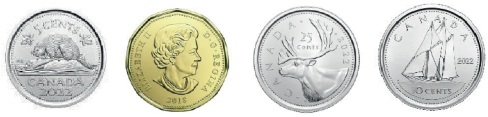	_____¢

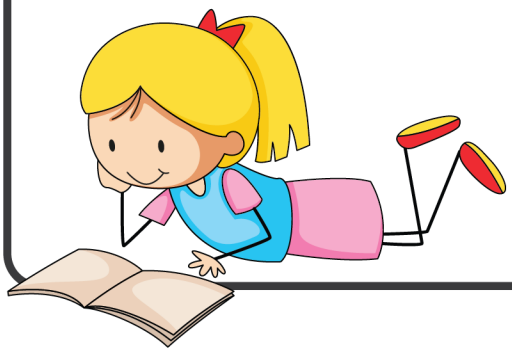

Brainor Free Teaching Worksheets for Kids