Date :

Name :

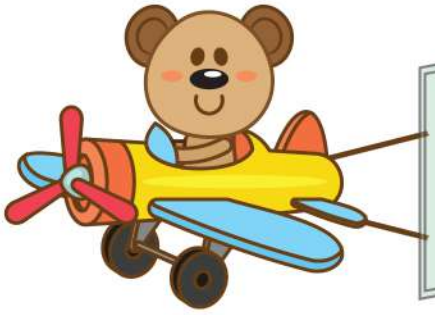

Doing Subtraction Using Ten Frames Worksheet

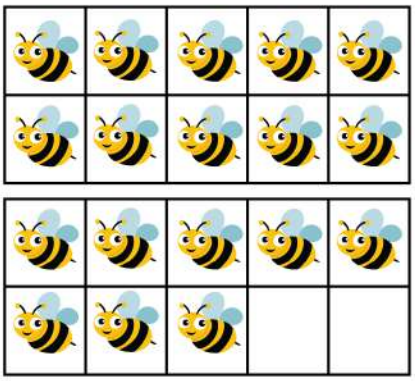

20 - ____ = 18

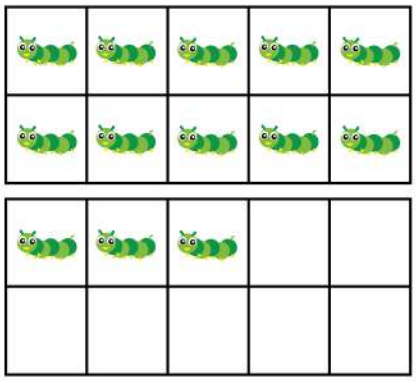

20 - ____ = 13

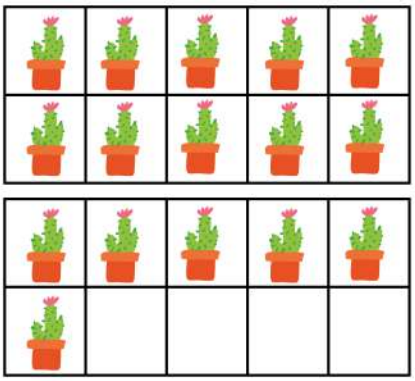

20 - ____ = 16

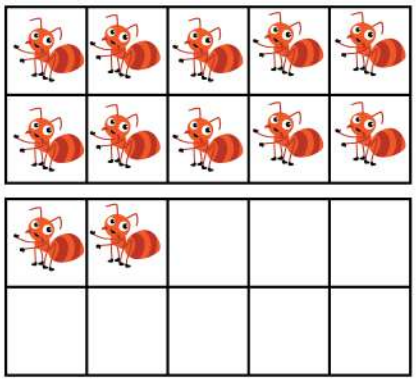

20 - ____ = 12

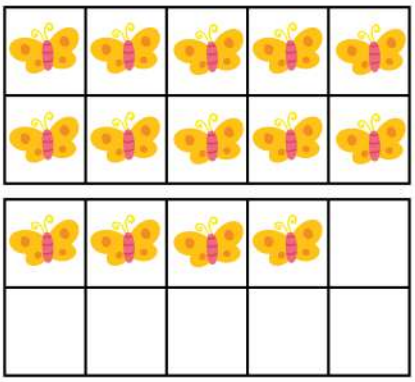

20 - ____ = 14

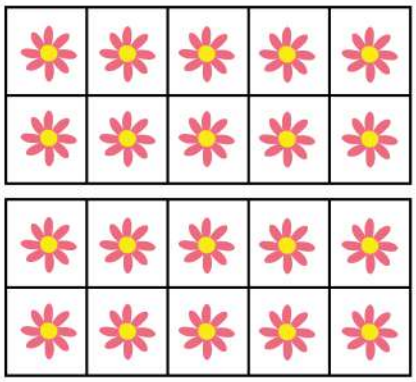

20 - ____ = 20

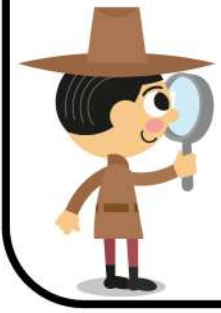

Brainor Free Teaching Worksheets for Kids