Date :

Name :

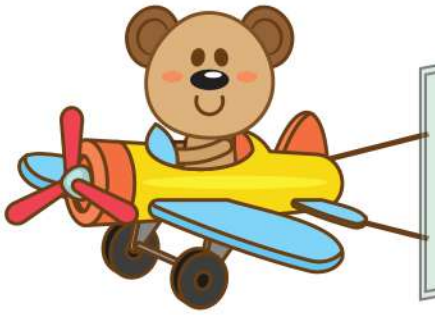

Counting Dots and Circling Correct Answers Using Ten Frames

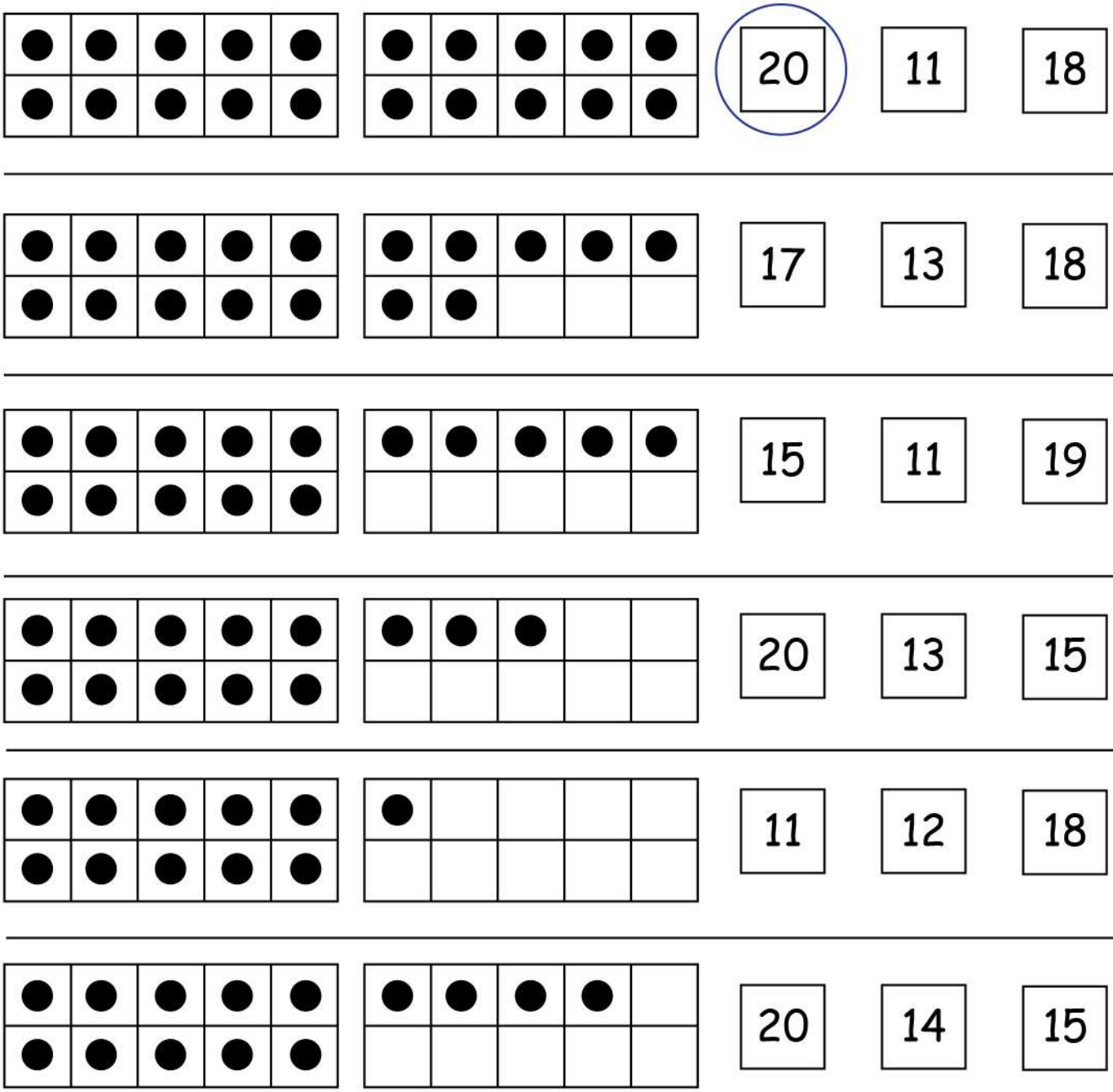

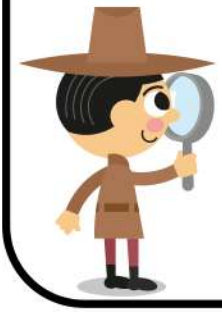

Brainor Free Teaching Worksheets for Kids