Date :

Name :

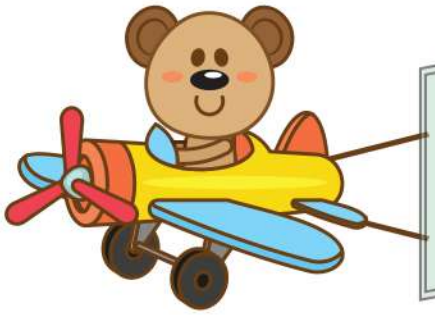

Counting Dots and Circling Correct Answers Using Ten Frames

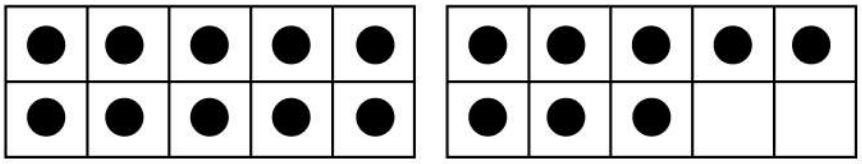

18 11 19

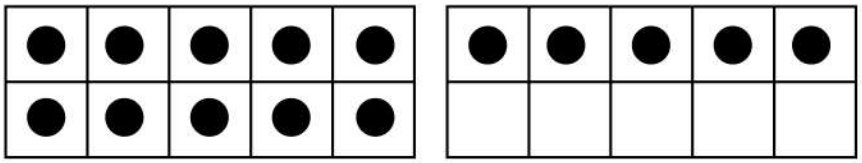

17 10 15

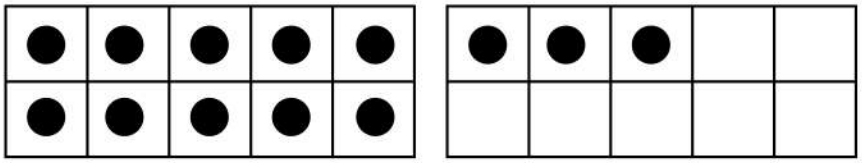

16 13 19

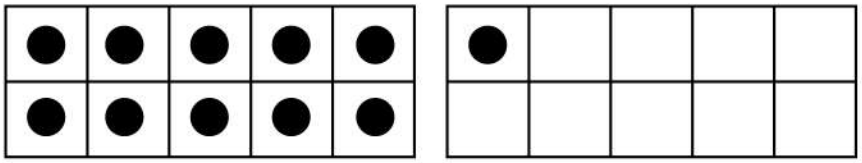

20 11 15

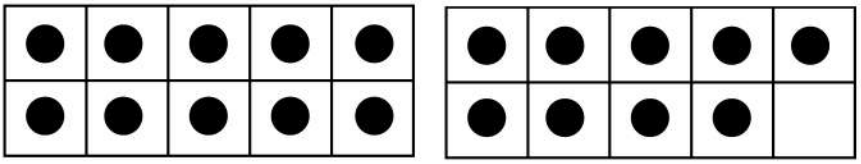

13 12 19

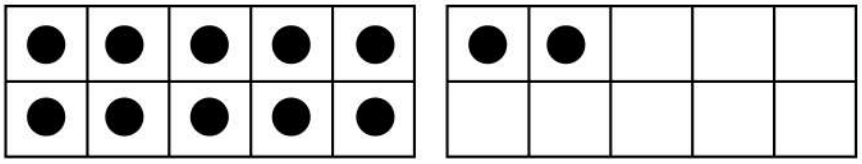

12 11 15

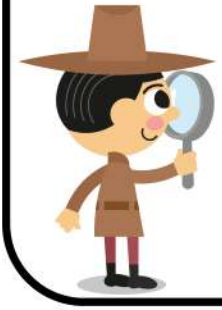

Brainor Free Teaching Worksheets for Kids