Date :

Name :

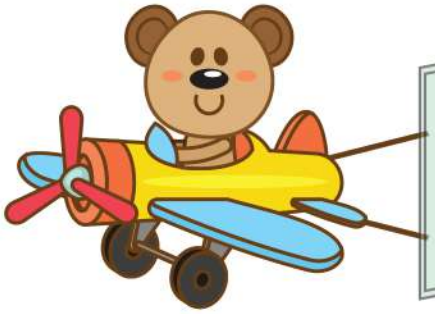

Counting Blocks and Identifying Tens and Ones Worksheets

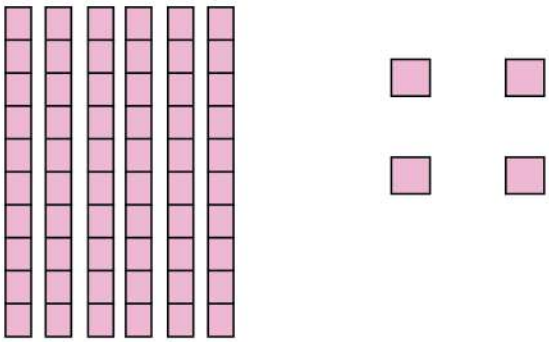

6 tens 4 ones

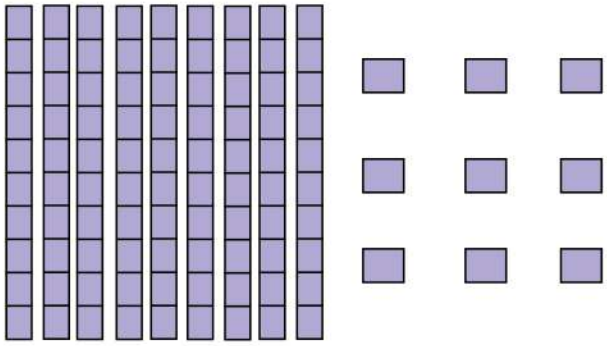

_____ tens _____ ones

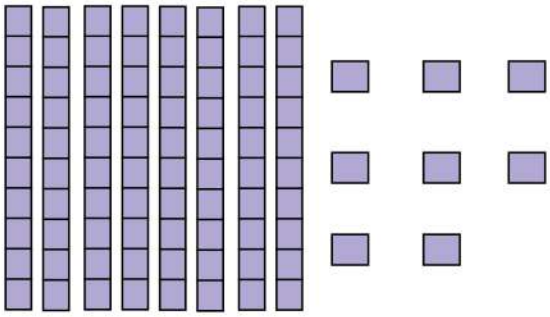

_____ tens _____ ones

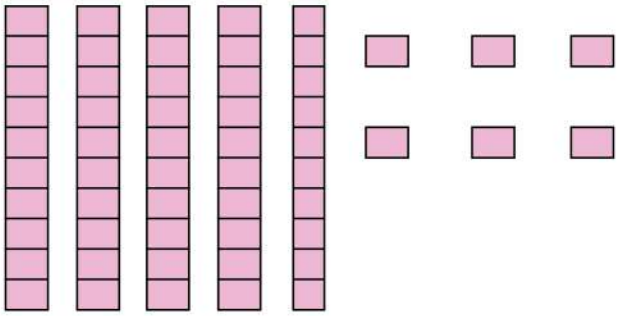

_____ tens _____ ones

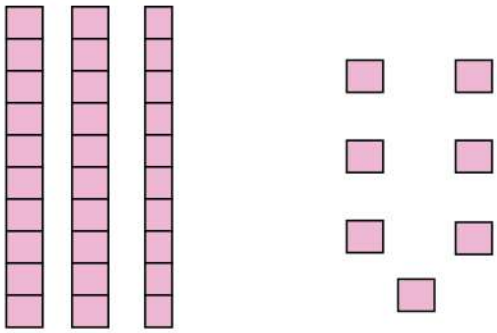

_____ tens _____ ones

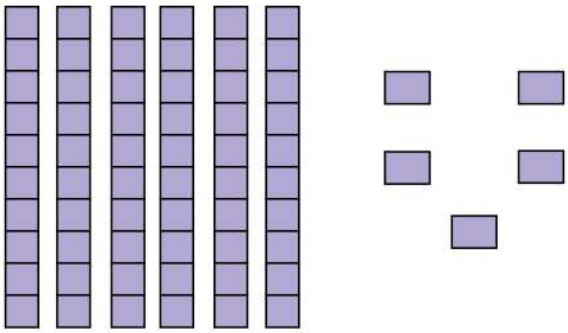

_____ tens _____ ones

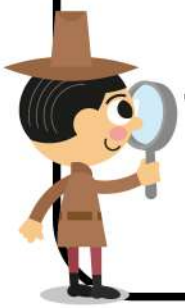

Brainor Free Teaching Worksheets for Kids