Name :

Date :

# Addition Worksheets with Pictures up to 20

## Addition and count the objects.

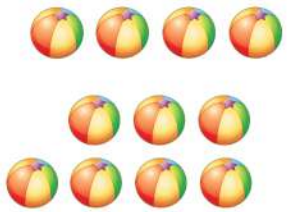

4
+ 7
_____
☐

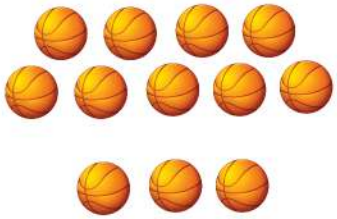

9
+ 3
_____
☐

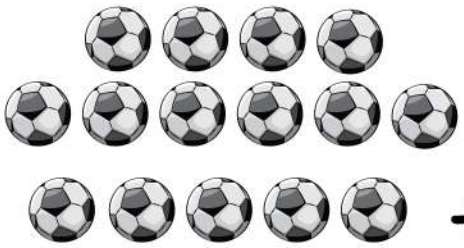

10
+ 5
_____
☐

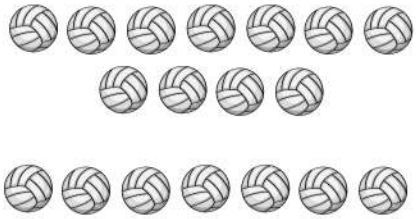

11
+ 7
_____
☐

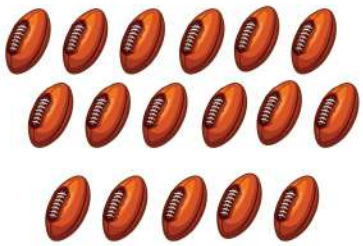

12
+ 5
_____
☐

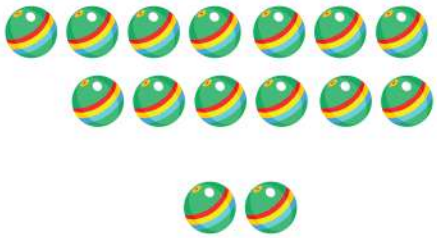

13
+ 2
_____
☐