Name :

Date :

Addition Worksheets with Pictures up to 20

Addition and count the objects.

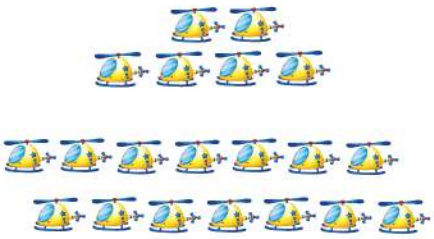

6
+ 14
_____
☐

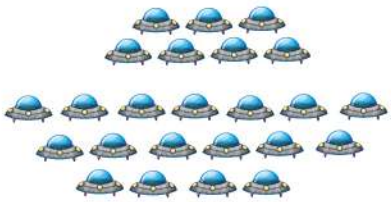

7
+ 17
_____
☐

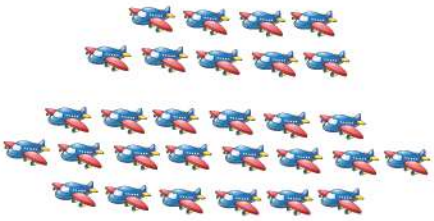

9
+ 20
_____
☐

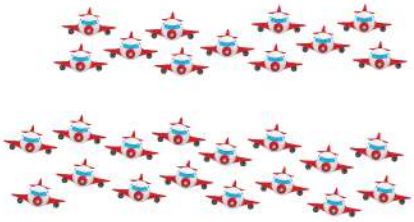

11
+ 16
_____
☐

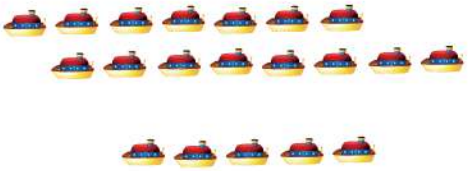

15
5
_____
☐

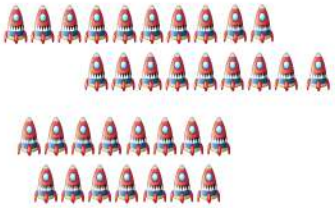

19
+ 15
_____
☐