Name :

Date :

Addition Worksheets with Pictures up to 20

Addition the correct number of values from tower objects.

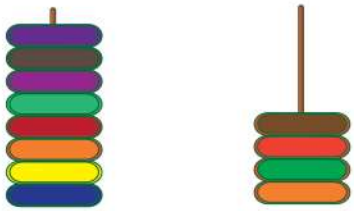

8 + 4 = 12

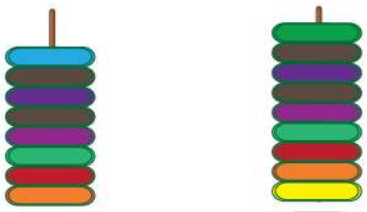

__ + __ = __

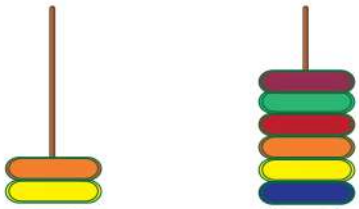

__ + __ = __

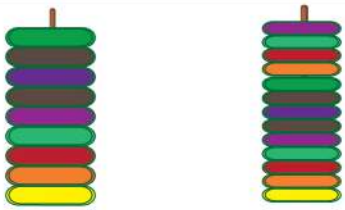

__ + __ = __

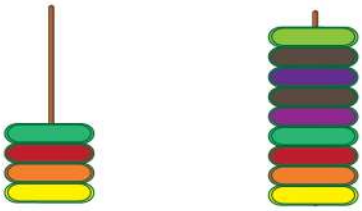

__ + __ = __

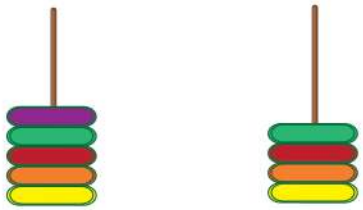

__ + __ = __

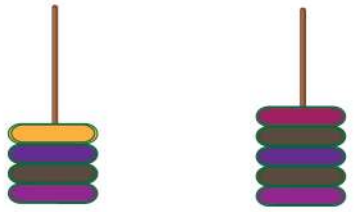

__ + __ = __

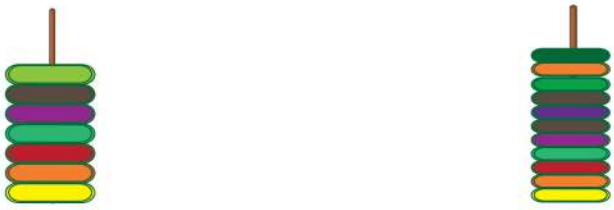

__ + __ = __

Brainor Free Teaching Worksheets for Kids