Name :

Date :

Addition with Pictures to 10

Addition from tower of objects.

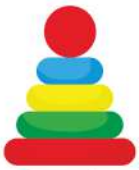
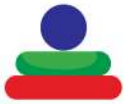

5 + 3 = 8

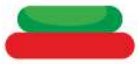
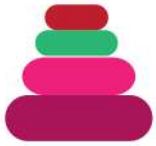

+ =

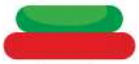
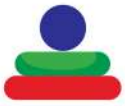

+ =

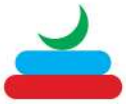
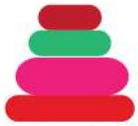

+ =

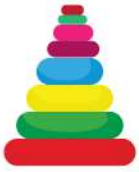
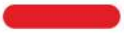

+ =

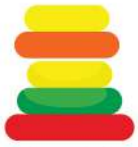
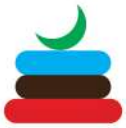

+ =

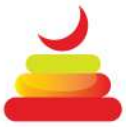
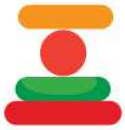

+ =

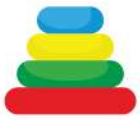
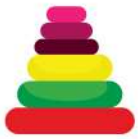

+ =

Brainor Free Teaching Worksheets for Kids