Name: _____

Worksheet on Finding Between Numbers up to 50

1. 2 3 4
2. 8 ___ 10
3. 15 ___ 17
4. 20 ___ 22
5. 13 ___ 15
6. 5 ___ 7
7. 25 ___ 27
8. 11 ___ 13
9. 10 ___ 12
10. 22 ___ 24
11. 28 ___ 30
12. 32 ___ 34
13. 37 ___ 39
14. 21 ___ 23

Brainor Free Teaching Worksheets for Kids