Name:_____

Matching Equal Parts Fractions Worksheets

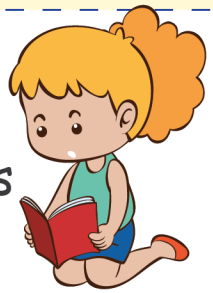

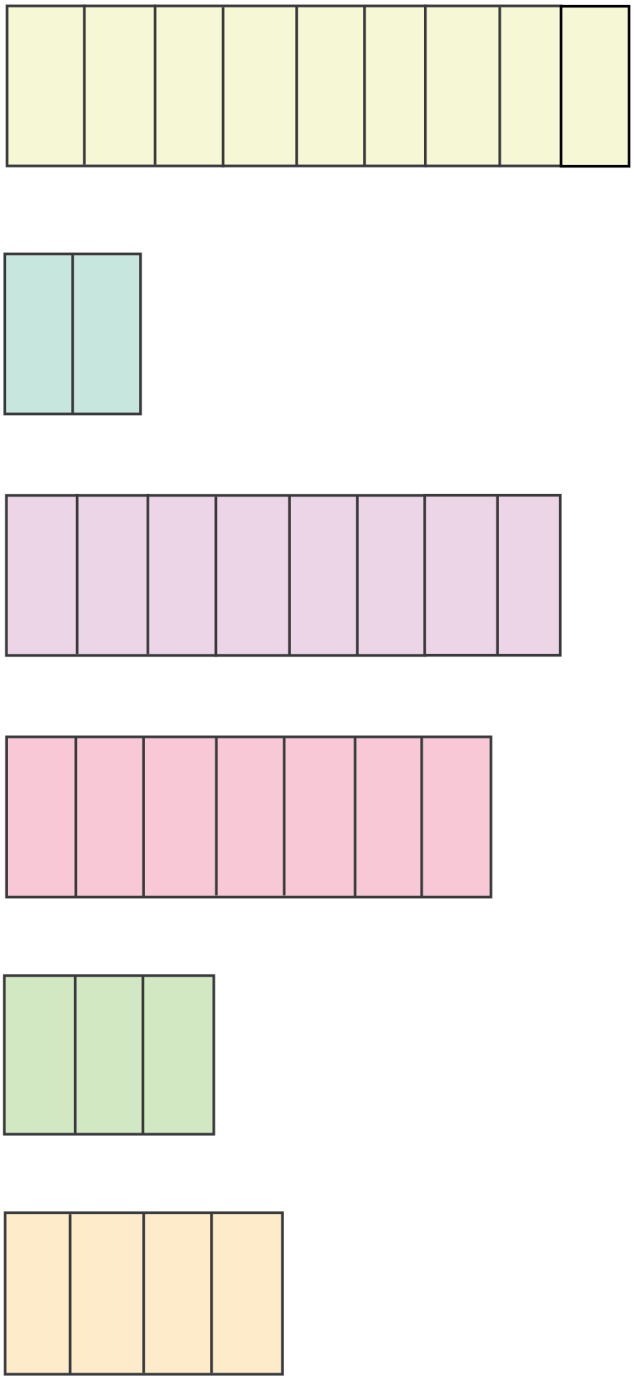

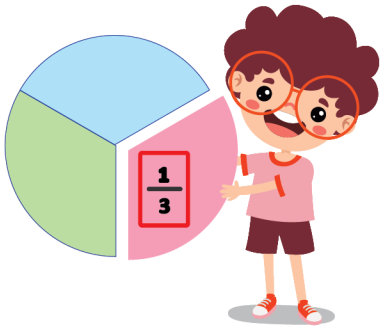

Draw arrows to connect the equally divided rectangle shapes with the corresponding numbers.

7

4

9

3

2

8

Brainor Free Teaching Worksheets for Kids