Name:_____

Matching Equal Parts Fractions Worksheets

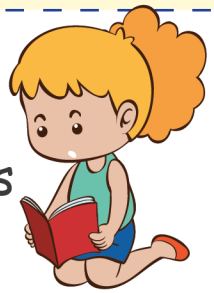

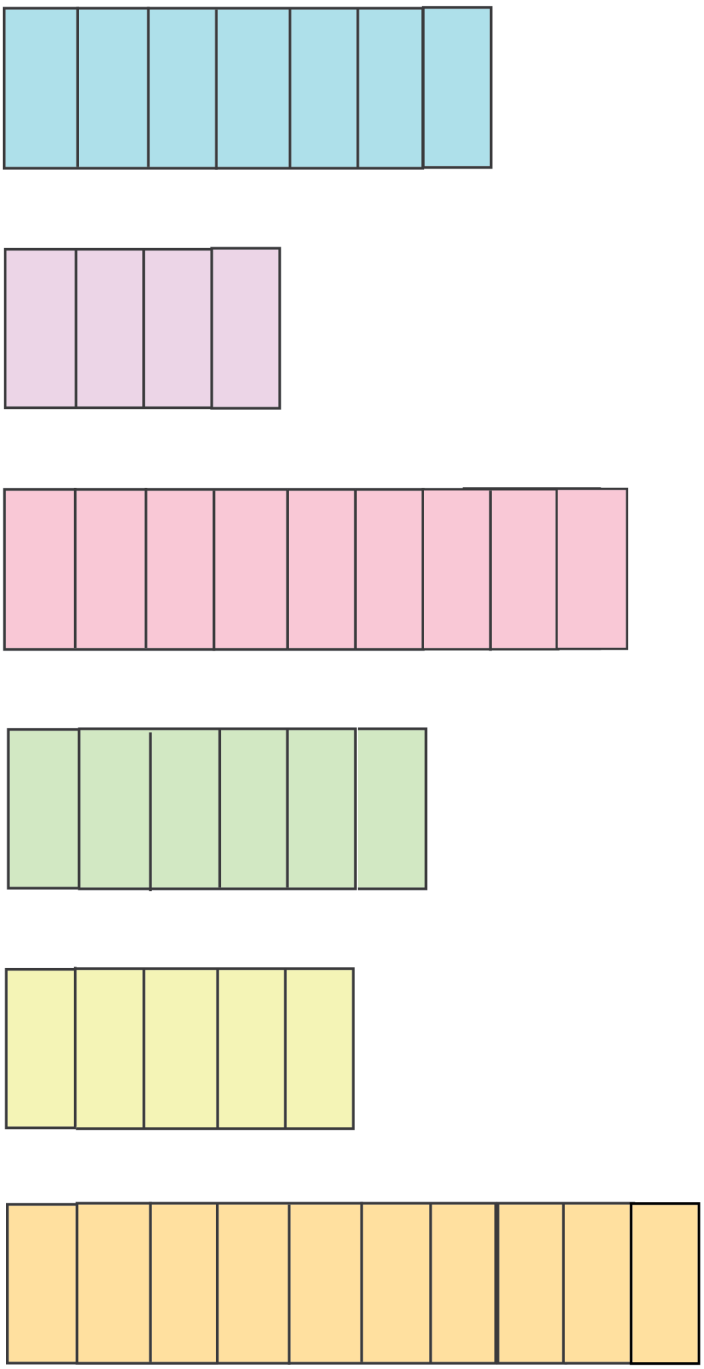

Draw arrows to connect the equally divided rectangle shapes with the corresponding numbers.

10

5

6

9

4

7

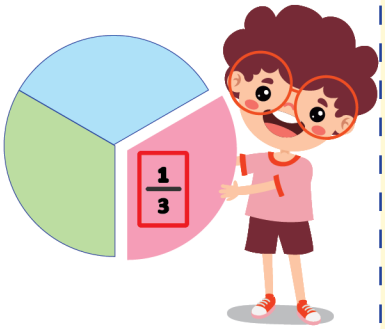

Brainor Free Teaching Worksheets for Kids