Name:_____

# Matching Equal Parts Fractions Worksheets

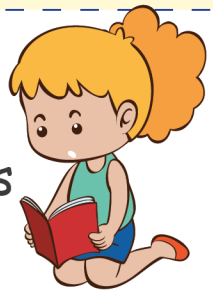

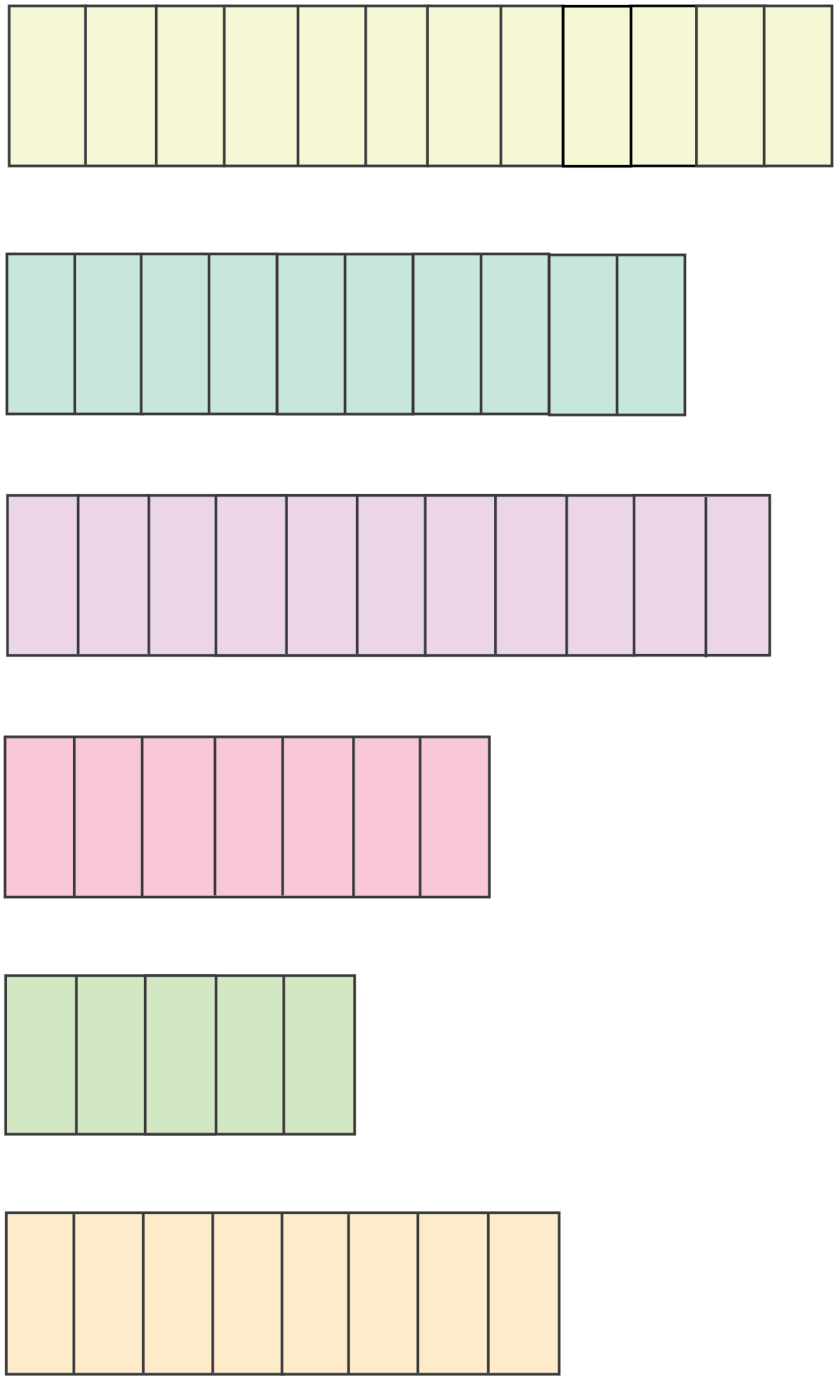

Draw arrows to connect the equally divided rectangle shapes with the corresponding numbers.

11

5

12

8

10

7

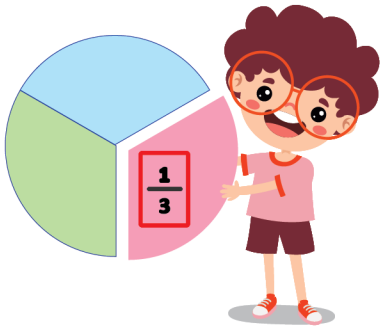


Brainor Free Teaching Worksheets for Kids