Name :

Date :

Making 10 Worksheets

Counting the dots and adding them to make 10.

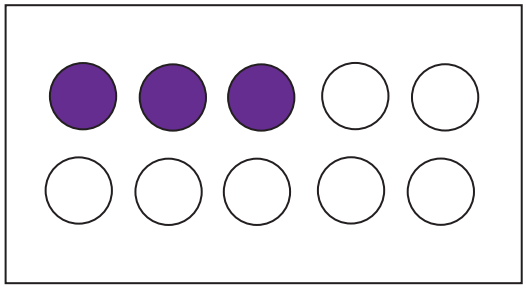

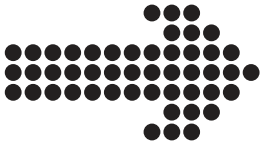

7 + ___ = 10

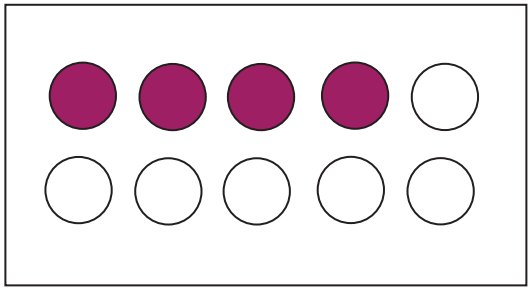

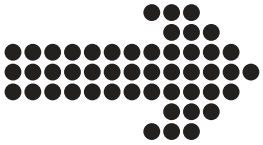

6 + ___ = 10

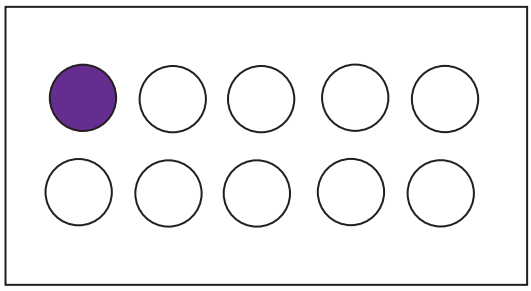

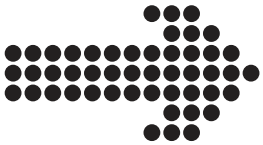

9 + ___ = 10

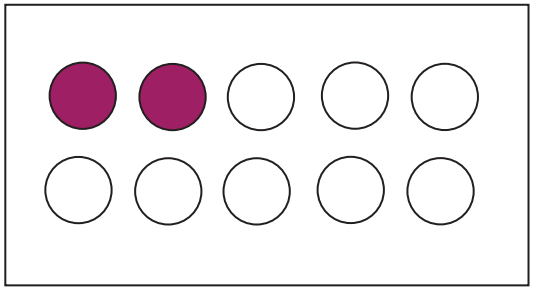

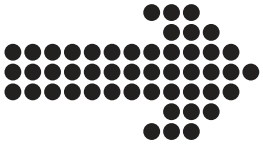

8 + ___ = 10

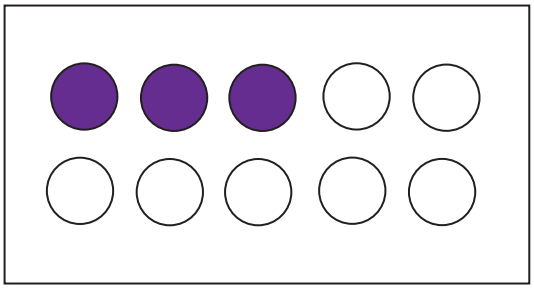

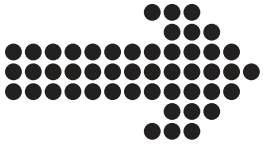

___ + 3 = 10

Brainor Free Teaching Worksheets for Kids