Name:_____

Coloring the Fractions

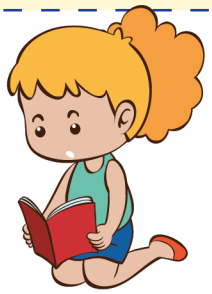

Shade in the sections of unshaded circles so that they match the fractions.

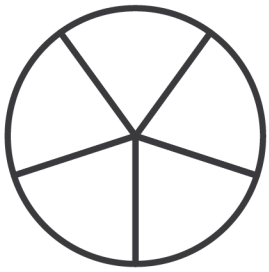

Color three fifth

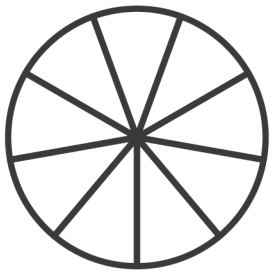

Color five ninths

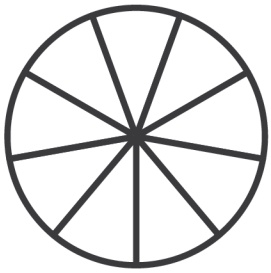

Color four ninths

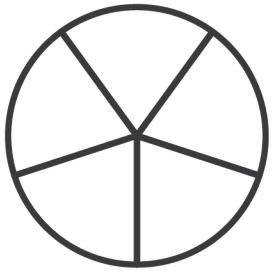

Color one fifth

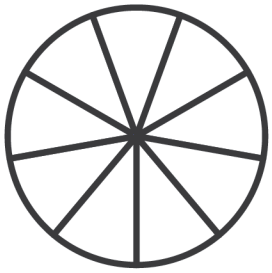

Color seven ninths

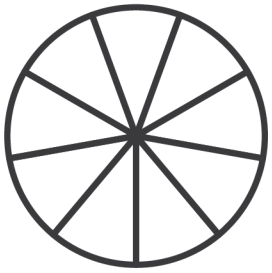

Color two ninths

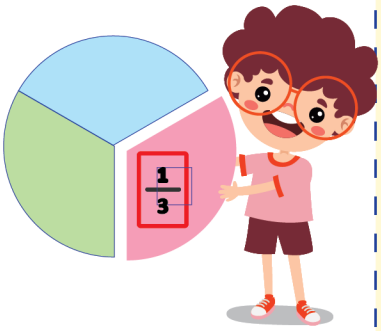

Brainor Free Teaching Worksheets for Kids