Name: _____

Worksheet on Finding Subtraction Result by Crossing out Items

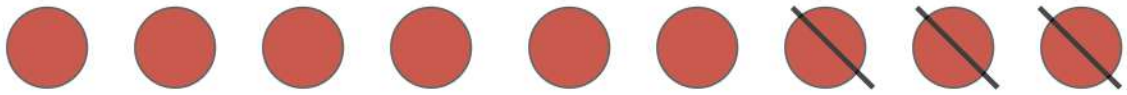

9 -

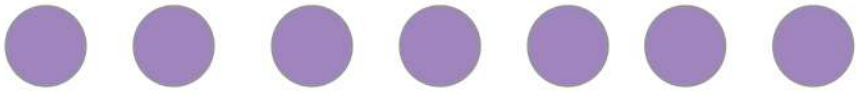

3 = 6 Total: 9

7 -

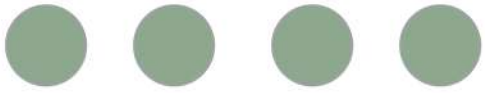

5 = ____ Total: ____

4 -

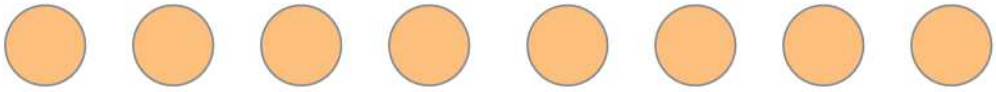

2 = ____ Total: ____

8 -

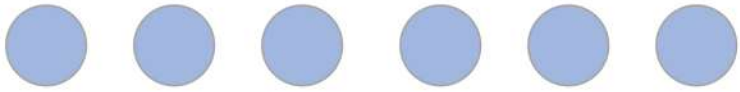

3 = ____ Total: ____

6 -

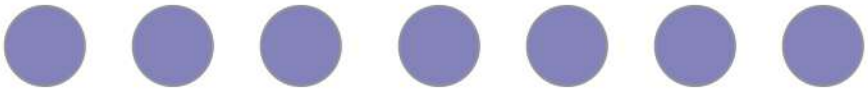

1 = ____ Total: ____

7 -

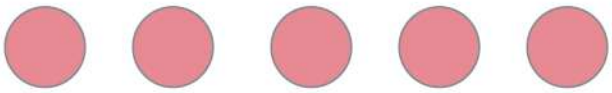

3 = ____ Total: ____

5 - 4 = ____ Total: ____

Brainor Free Teaching Worksheets for Kids