Name: _____

Worksheet on Making Subtraction Sentence with Pictures

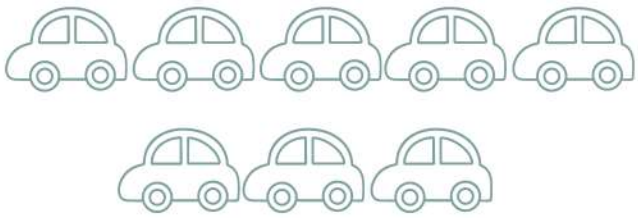

5 - 3 = 2

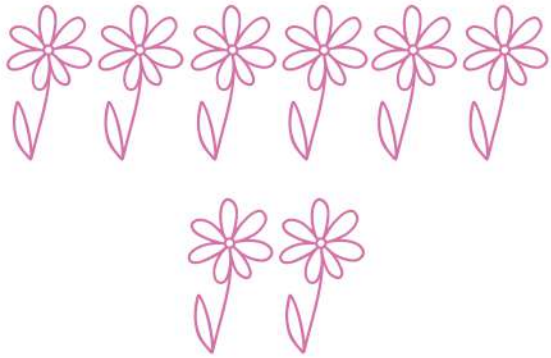

_____ - _____ = _____

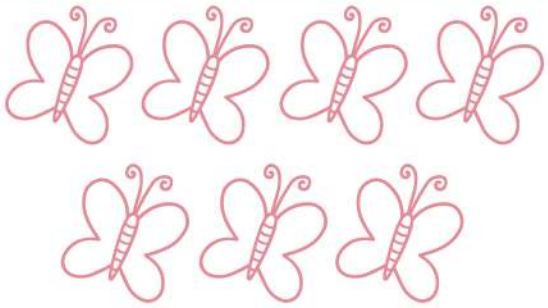

_____ - _____ = _____

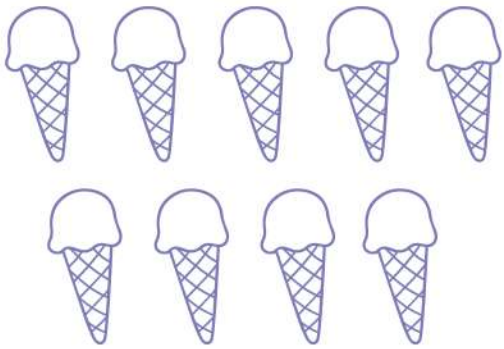

_____ - _____ = _____

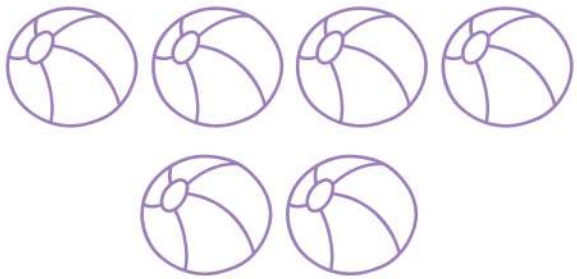

_____ - _____ = _____

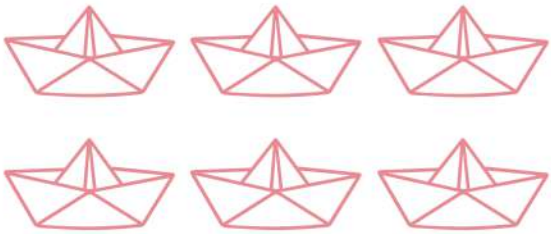

_____ - _____ = _____

Brainor Free Teaching Worksheets for Kids