Name: _____

Worksheet on Making Subtraction Sentence with Pictures

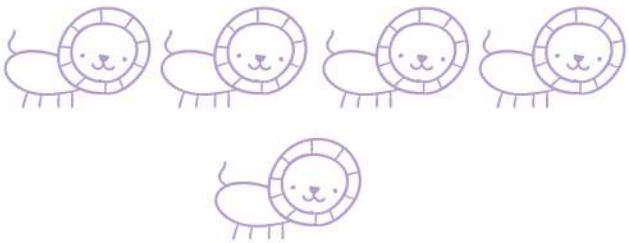

_____ - _____ = _____

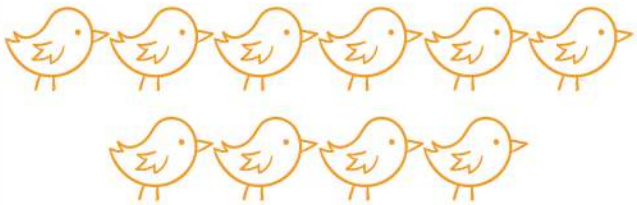

_____ - _____ = _____

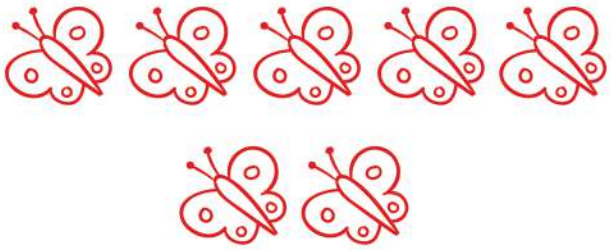

_____ - _____ = _____

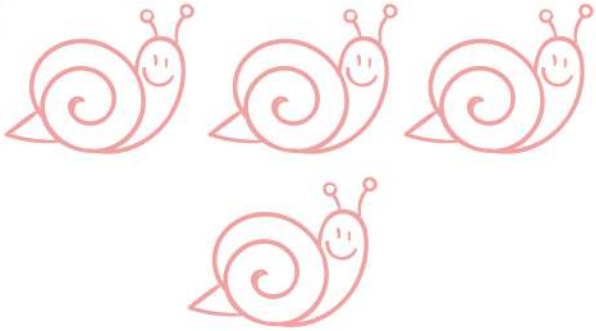

_____ - _____ = _____

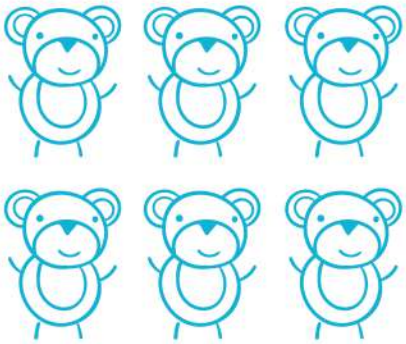

_____ - _____ = _____

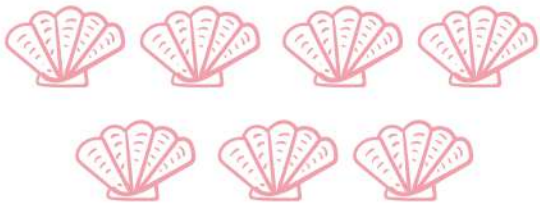

_____ - _____ = _____

Brainor Free Teaching Worksheets for Kids