Name: _____

Worksheet on Space-Themed Subtraction with Pictures

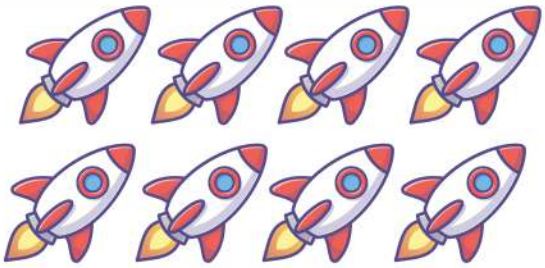

- 3 = 5

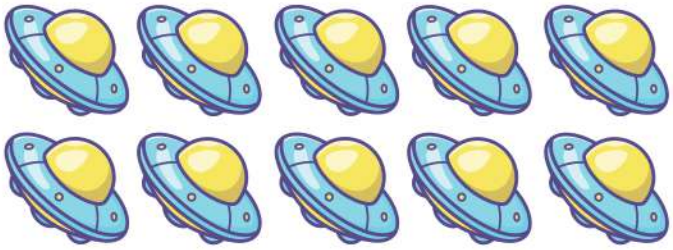

- 9 = ☐

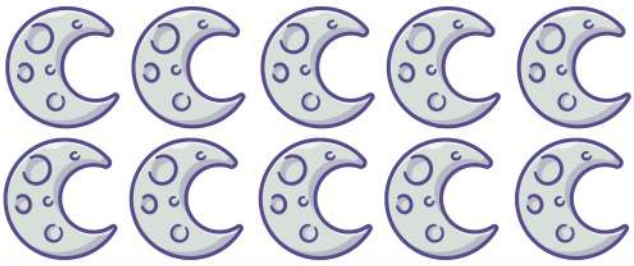

- 5 = ☐

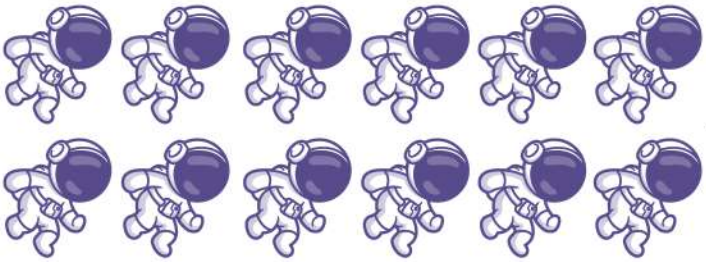

- 7 = ☐

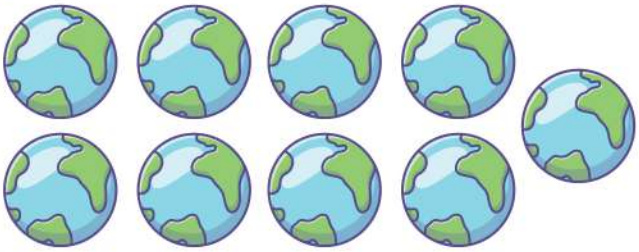

- 4 = ☐

Brainor Free Teaching Worksheets for Kids