Name: _____

Worksheet on Space-Themed Subtraction with Pictures

9 - 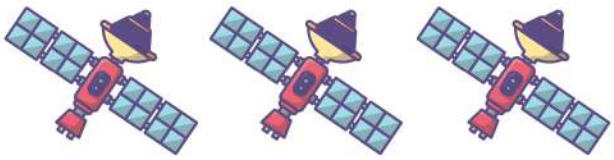 = ☐

☐

12 - 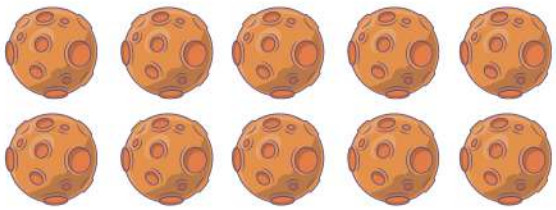 = ☐

☐

10 - 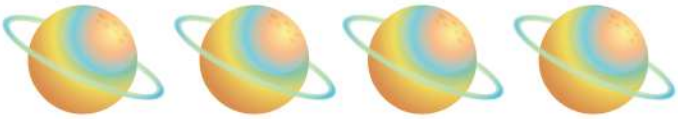 = ☐

☐

7 - 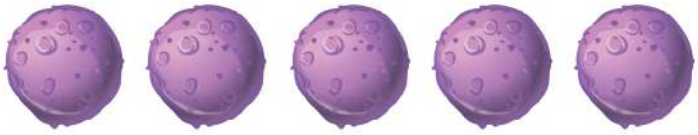 = ☐

☐

Brainor Free Teaching Worksheets for Kids