Name: _____

Worksheet on Finding Subtraction Result by Crossing out Items up to 20

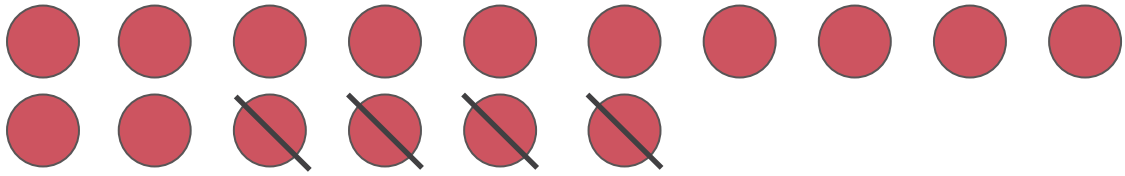

16 - 4 = 12

Total: 16

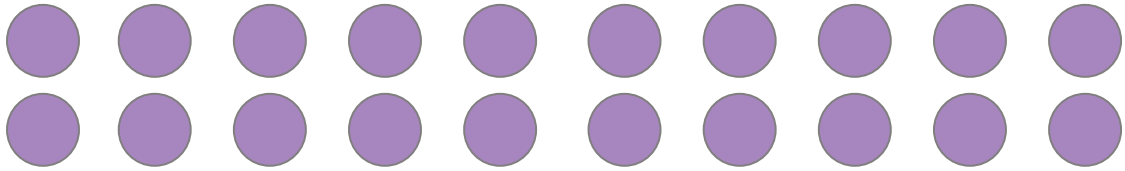

20 - 8 = ____

Total: ____

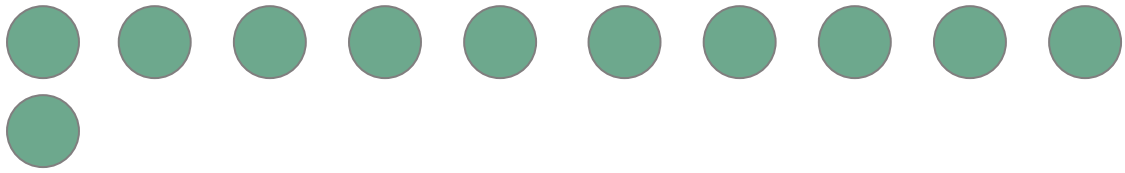

11 - 3 = ____

Total: ____

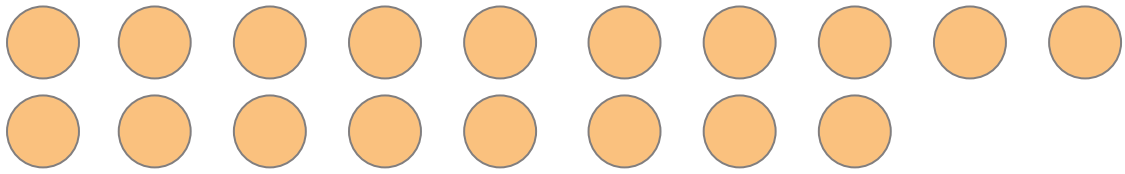

18 - 6 = ____

Total: ____

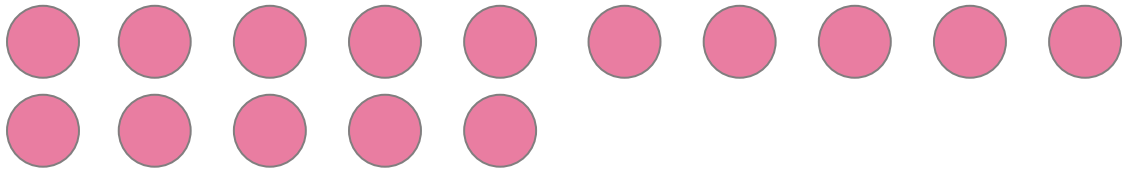

15 - 5 = ____

Total: ____

Brainor Free Teaching Worksheets for Kids