Name: _____

Worksheet on Filling Missing Numbers in Subtraction with Pictures up to 20

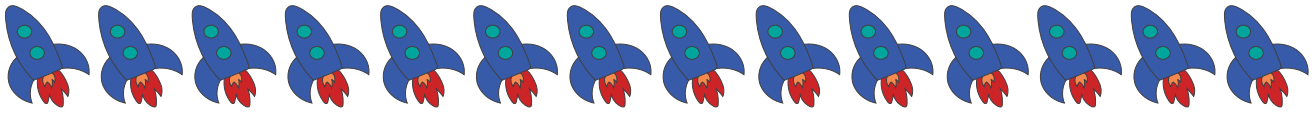

14 - 8 = 6

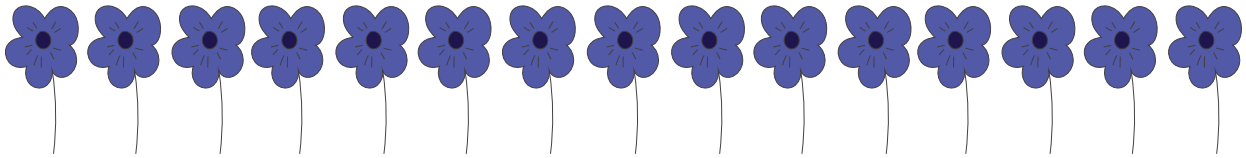

20 - ____ = ____

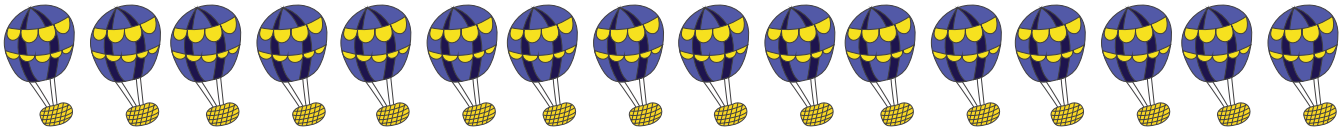

____ - 10 = ____

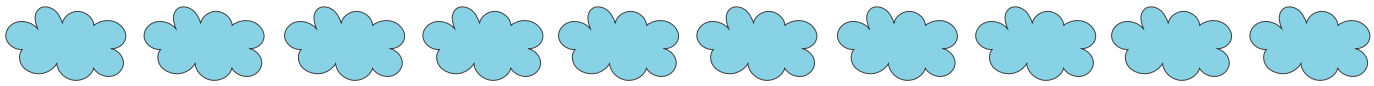

____ - 5 = ____

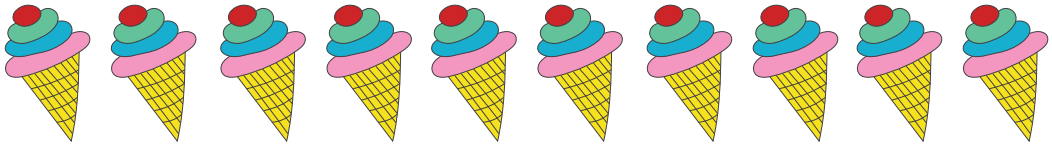

17 - ____ = ____

Brainor Free Teaching Worksheets for Kids